LABASA SANGAM (SKM) COLLEGE

Name: _____

SUPPLEMENTARY WORKSHEET: 1

BASIC TECHNOLOGY – YEAR: 9 - 2021

Question :1

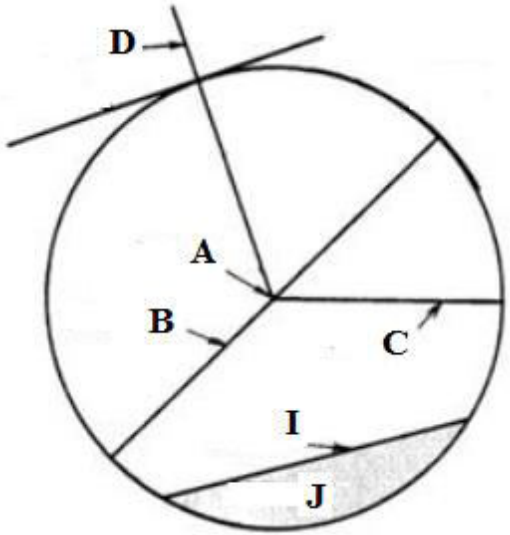

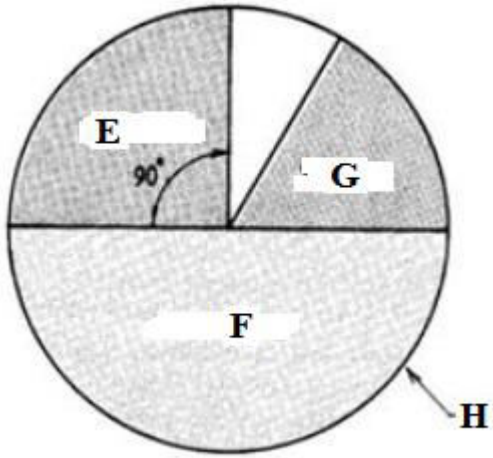

Parts of Circle **(10 marks)**

Circle is a plane figure bounded by continuously curved lines. In the spaces provided below, smartly write down the parts labelled **A – J.**

A _____ **F** _____

B _____ **G** _____

C _____ **H** _____

D _____ **I** _____

E _____ **J** _____

SHEET 2

Name: _____

Multiple choice questions (6 marks)

1. OHS stands for:
   A. Occupational, health and safety.
   B. Occasional, health and safety.
   C. Occupational, hazard and safety.
   D. Occupational, health and security.

2. Which type of tool should **not** be used?
   A. Tools with good handles.
   B. Tools with blunt cutting edge.
   C. Tools with sharp cutting edge.
   D. None of the above.

3. The safety of workers in a workshop is directly related to
   A. Practicing safe work habits
   B. Wearing clean and neat clothes
   C. The availability of new tools and equipment
   D. The supervisory ability of the workshop instrument

4.

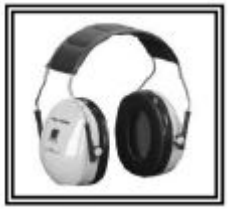

The safety equipment shown on the right is called
   A. Ear plug
   B. Ear muff
   C. Ear piece
   D. Ear phones

5. Which of the following is a personal safety rule?
   A. Wearing safety shoes
   B. Passing sharp tools with handle first
   C. Starting a saw with three back strokes
   D. Keeping all parts of the body behind the cutting edge

6. OHS stands for;
   A. Occupied health and safety
   B. Occupational health and safety
   C. Occupational housing ad safety
   D. Occupational health and sound

7.

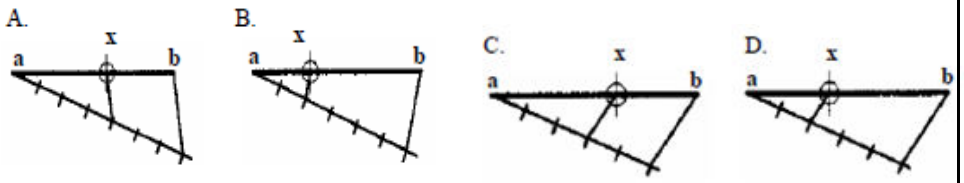

In which of the diagrams given below is the line **ab** divided into the ratio of 2:3?

SHEET 3

Name: _____

8.

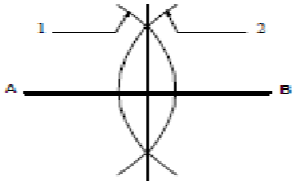

Name the process shown in the diagram.
   A. Bisecting the line AB
   B. Quadrisecting the line AB
   C. Bisecting arc 1
   D. Quadrisecting arc 2

9.

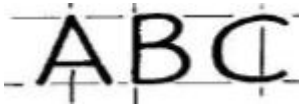

Which type of lettering is shown below
   A. Horizontal
   B. Vertical
   C. Oblique
   D. Incline

10.

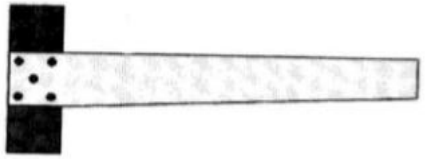

Name the given drawing instrument
   A. Ruler
   B. Tee square
   C. Set square
   D. Compass

Circle the letter that represents the **best** answer

1	A	B	C	D
2	A	B	C	D
3	A	B	C	D
4	A	B	C	D
5	A	B	C	D
6	A	B	C	D
7	A	B	C	D
8	A	B	C	D
9	A	B	C	D
10	A	B	C	D

LABASA SANGAM (SKM) COLLEGE

Name: _____

SUPPLEMENTARY WORKSHEET: 2

BASIC TECHNOLOGY – YEAR: 9 - 2021

TOPIC: RATIO, QUADRISECT, BISECT, DRAWING INSTRUMENTS AND POLGONS

1.

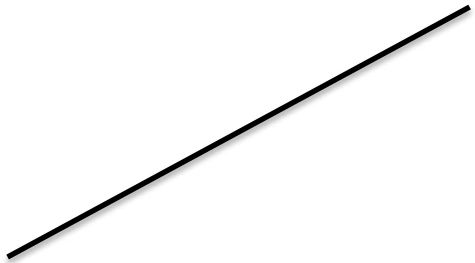

Divide the given line into the ratio of 3:1:2. **(3 marks)**

2.

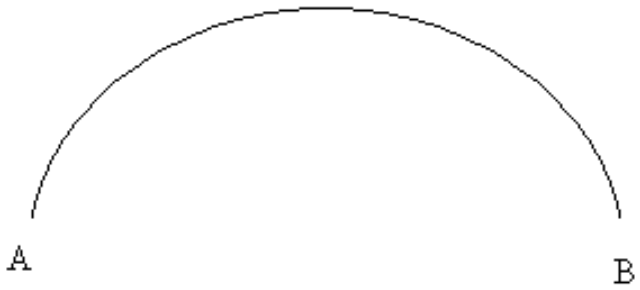

Bisect the given arc **AB**. **(3 marks)**

3.

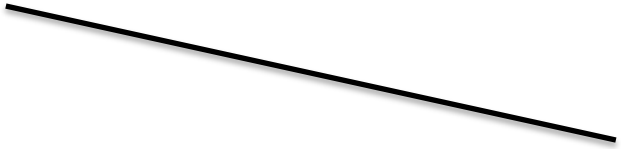

Quadrisect the given line. **(3 marks)**

4. Write the name of the following drawing instruments & state its uses. **(3 marks)**

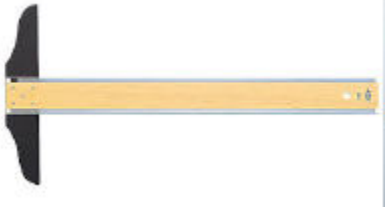	Name: _____ Use:_____ _____ _____ _____
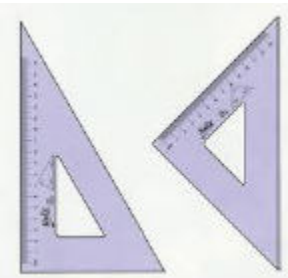	Name: _____ Use:_____ _____ _____ _____
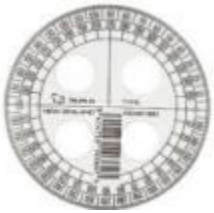	Name: _____ Use:_____ _____ _____ _____

5. Write the following sentence using sloping style of lettering. **(2 marks)**

THE QUICK BROWN FOX JUMPS OVER THE LAZY DOG

_____
_____
_____
_____
_____
_____

6. Identify the following symbols. **(1 mark)**

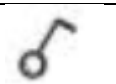	
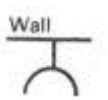	

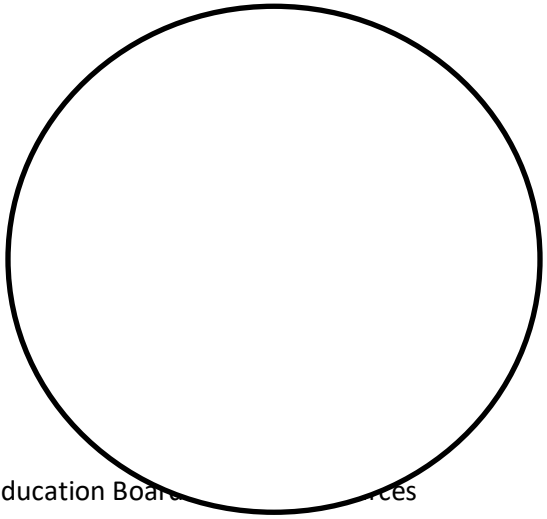

POLYGONS **(5 marks)**

Given: Below is a circle
Required: Construct a regular pentagon within the given circle.

SHEET 2 Name: _____

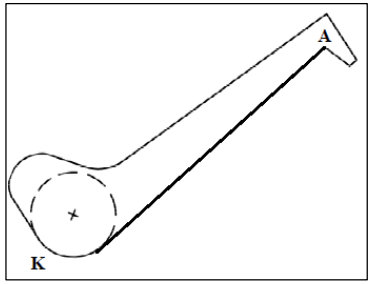

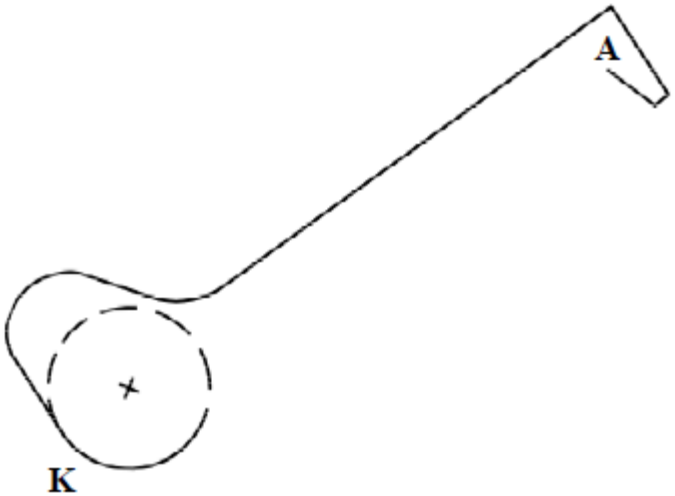

TANGENTS **(4 marks)**

The figure shows an incomplete logo for a hurling club.
Complete the logo by constructing a tangent from point A to circle K.Show all constructions.

LABASA SANGAM (SKM) COLLEGE

Name: _____

SUPPLEMENTARY WORKSHEET: 3

BASIC TECHNOLOGY – YEAR: 9 - 2021

PATTERN DESIGN

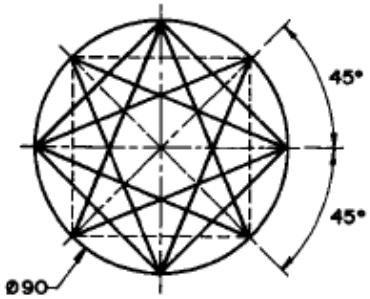

Given on the right is a pattern. Redraw the pattern to full size on the center line provided using the measurements given in the pattern. ***(6 marks)***

PATTERN DESIGN (6 marks)

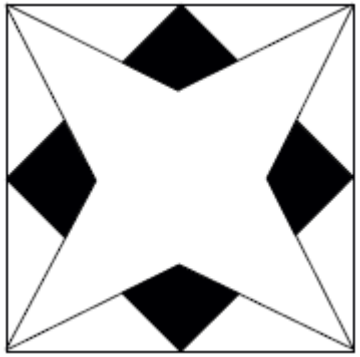

Given: Below is a pattern

Required: Using your set squares reproduce the given pattern in the box provided. **(5 marks)**

Apply appropriate rendering. **(1 mark)**

SHEET 2

Name: _____

ELLIPSE (10 marks)

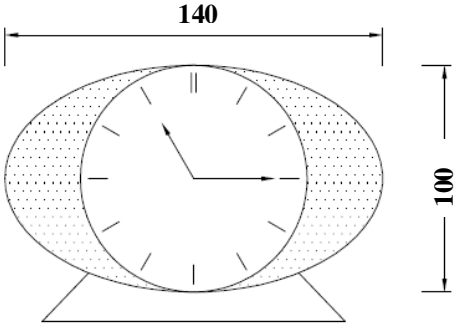

Given: A table clock with elliptical frame

Required: Construct the elliptical frame to full size **(9 marks)**

Name the method of construction used: _____ **(1 mark)**

Correct use of lines	1	
Intensity of lines	1	
Accuracy	1	
Neatness	1	
Correct method	1	
Construction lines used	1	
Correct shape	1	
Correct size	1	
Correct position	½	
Visible outline	½	
Correct name	1	