1076 NADI SANGAM SCHOOL

YEAR 1- MATHS

WORKSHEET 1

1. Fill in the missing numbers by counting backwards

20	19		17		

13	12		10		8

2. Write the number that comes in between

15		17

11		13

3. Colour the bigger number

18 16

9 14

4. Colour the smaller number

11 10

15 12

5. Match the number to the number names

Number	Number Name
17	nineteen
12	fourteen
19	sixteen
14	seventeen

16 twelve