BA SANGAM COLLEGE

Year 9

Basic Science

Worksheet 5

Sub strand: Living together

1. Define **Tropism.**

_____

2. Complete the table below by identifying and describing the type of tropism in each diagrams.

Diagram	Name	Description
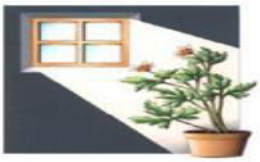		
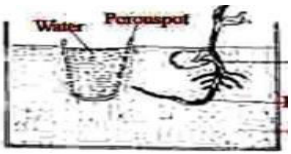		
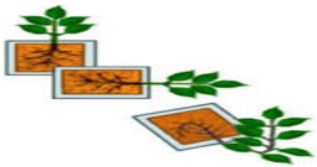		
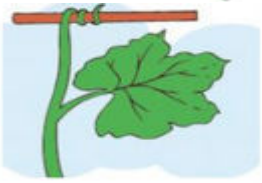		

3. Plants are called _____ and animals are called consumers.

4. Animals that eat only plants are called _____ and animals that eat only animals are called _____.

5. _____ are animals that eat both plants and animals.

6. What are decomposers?

_____

7. Two examples of decomposers are: _____ and _____.

8. Identify and describe the type of symbiotic relationship shown in each pictures.

Picture	Name	Description
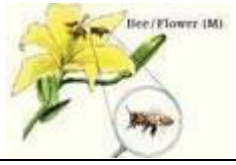		
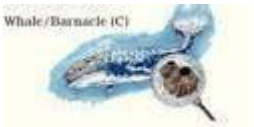		
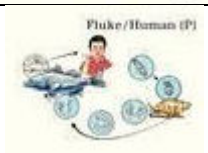		

9. Define:

a. Biotic factors -

_____

b. Abiotic factors -

_____

10.

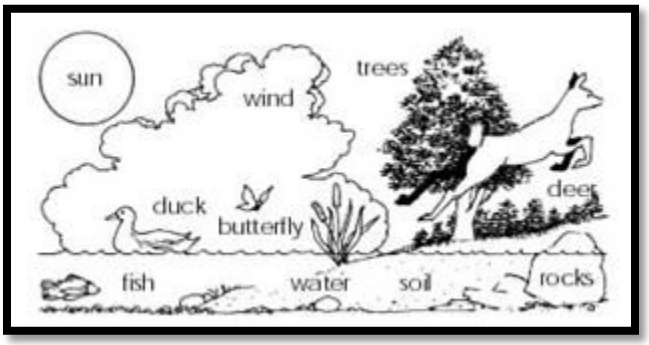

Identify at least four biotic and abiotic factors from the picture given below.

Abiotic factors	Biotic factors
_____	_____
_____	_____
_____	_____
_____	_____