**SUVA SANGAM COLLEGE**
**YEAR 10**
**BASIC TECHNOLOGY**
**WORK SHEET 4**

## Topic – Hand tools

1 Label the parts of the tool shown?

a.

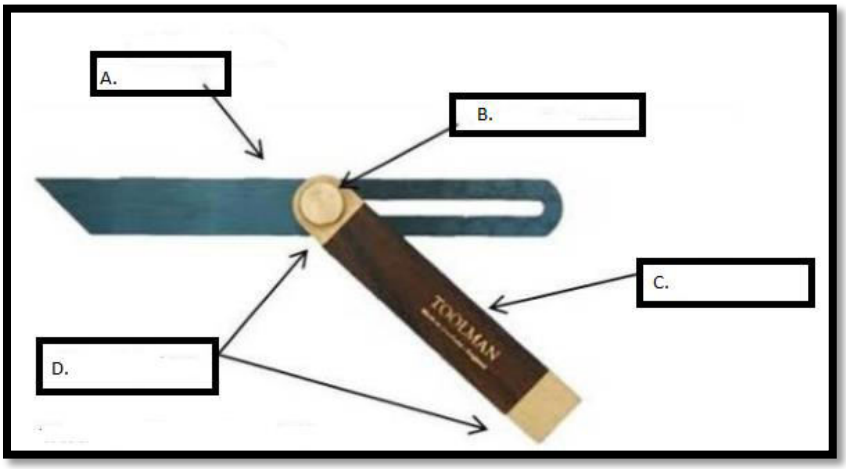

**Tool Name** – Sliding Bevel

b.

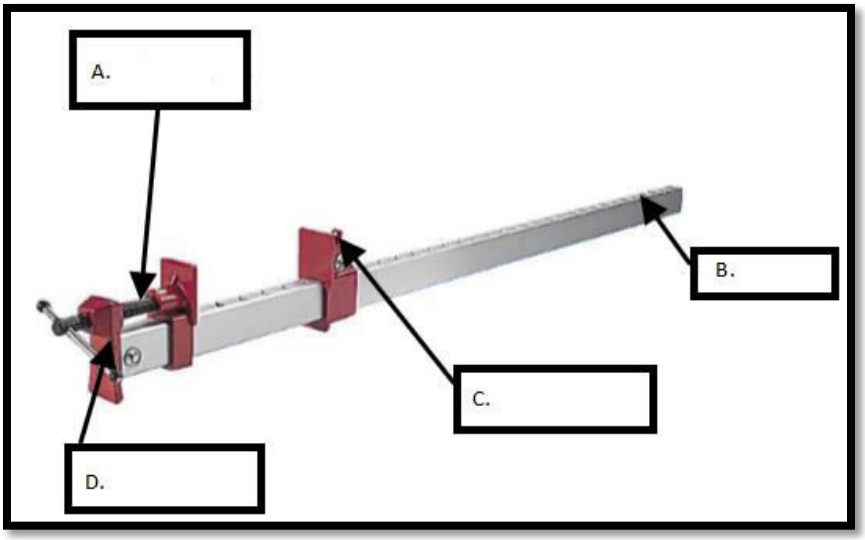

**Tool Name** – Sash Cramp

2.

a.

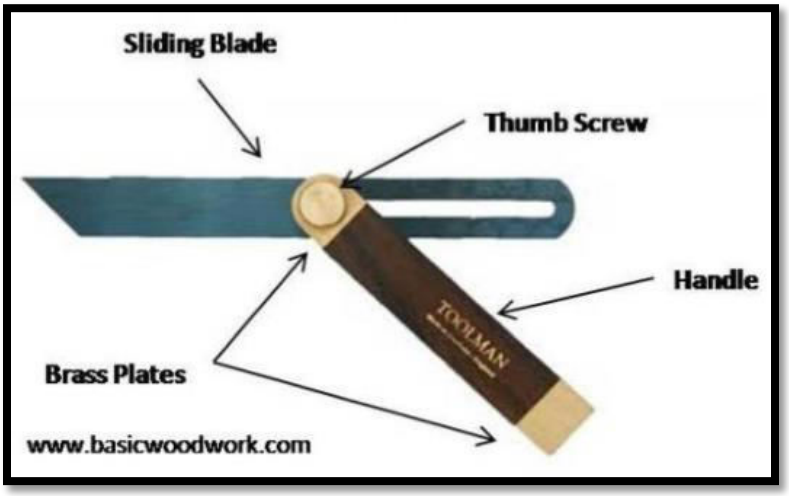

Sliding Bevel

b.

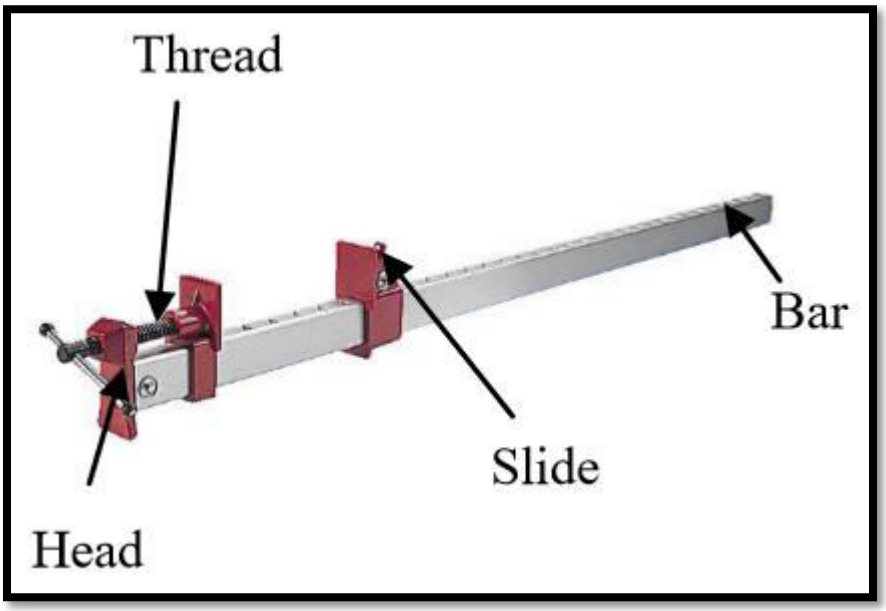

Sash Cramp