**NADRALA SANGAM SCHOOL**

**MATHEMATICS**

**YEAR 3**

**WORKSHEET 2**

**A. Addition**

Solve the following Word Problems.

1. Ana planted 12 flowers on Monday and 23 flowers on Tuesday. How many flowers did Ana plant on the 2 days?

2. Seru saw 7 lizards crawling on the tree and 3 lizards under a rock. How many lizards did he see altogether?

3. Singh planted 21 cabbage seeds, 12 tomato seeds and 5 baigani seeds. How many seeds did Singh plant altogether?

4. My mother caught 4 fish and my sister caught 31 fish. How many fish were caught altogether?

5. I had a packet of pencils with 50 pencils inside. My father bought another 25 pencils. How many do I have altogether?

**B. <u>Subtraction</u>**

Solve the following Word Problems.

1. Sera planted 54 cabbages. 21 of the cabbages died. How many cabbage plants were left?

2. Seru saw 17 fish swimming in the pond. 5 of the fish swam away. How many fish were left in the pond?

3. We have 24 dogs. 2 of the dogs ran away. How many dogs do we have left?

4. My mother gave me a packet of 56 lollipops. I shared 13 lollipops to my sister. How many lollipops were left with me?

5. I had a packet of pencils with12 pencils inside. I lost 6 pencils. How many pencils do I have left?

## C. Multiplication

**Solve the following problems.**

***Example:***

There are 3 rows of seats.
There are 5 seats in each row.
How many seats are there?

***Answer:***

3 rows × 5 seats = 15 seats.
3 × 5 = 15

1. There are 2 chairs.
   Each chair has 4 legs.
   How many legs are there?

2. There are 5 people standing in a line.
   Each person has 2 legs.
   How many legs are standing in the line?

3. There are 4 rows.
   Each row has 4 banana plants planted.
   How many banana plants are there altogether?

4. There are 6 packets of pencils.
   Each packet has 3 pencils.
   How many pencils are there?

## D. Division

**What is Division?**

It is sharing equally between groups or between people.

Example:

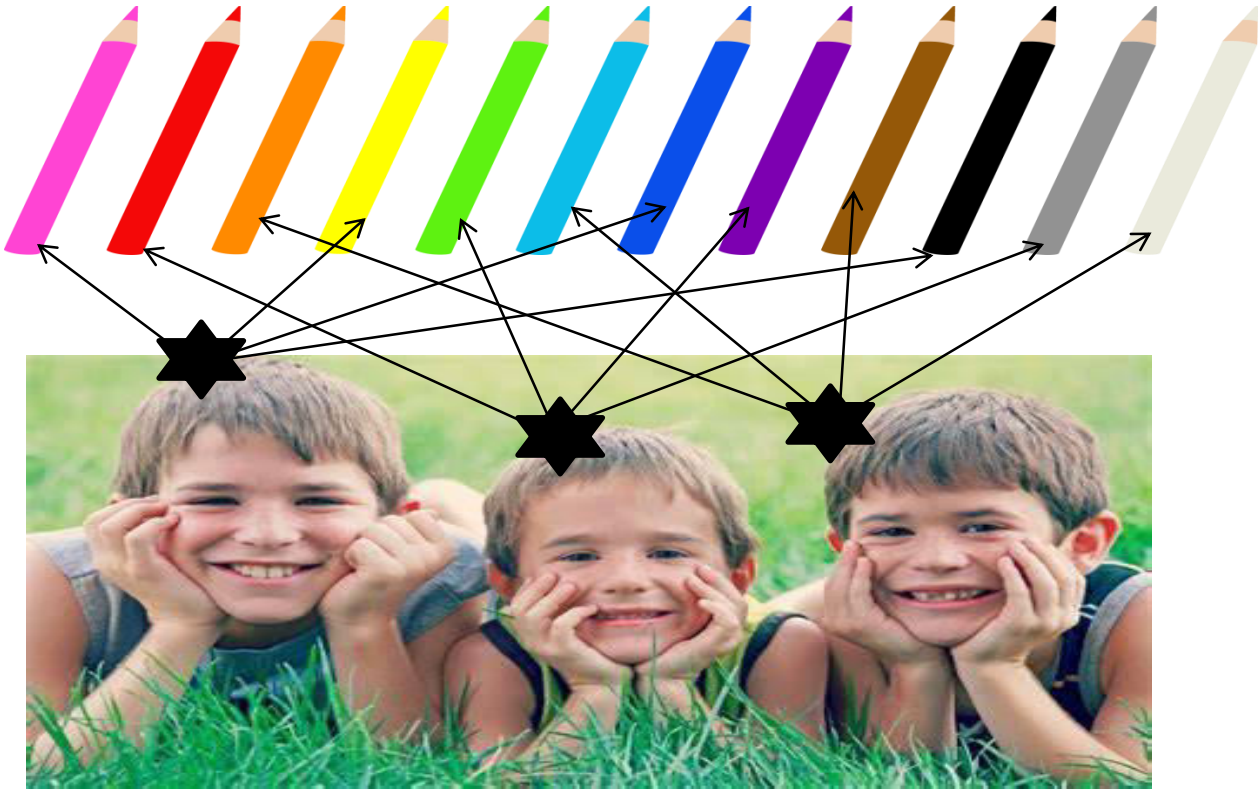

Share the 12 pencils amongst 3 boys. 12 ÷ 3 = ____

The pencils are shared equally to the 3 boys. So, each boy will get 4 pencils.

So, 12 pencils ÷ 3 boys = 4 pencils

12 ÷ 3 = 4

***Solve the following problems. Draw to show your working.***

1. Share 4 apples between 2 children. How many apples will one child get?

2. Share 15 lollies to 5 girls. How many lollies will one girl get?

3. Plant 20 tomato seeds in 4 plots in the garden. How many tomato seeds will be planted in one plot?