2036 Penang Sangam Primary School
Year 7
Mathematics
Worksheet 5

Strand	Measurement
Sub Strand	Length/Area
Content Learning Outcome	Express length and distance to measure area and perimeter using appropriate units.

Perimeter

1. **Perimeter** is the distance all the way around the outside of a 2D shape.
2.

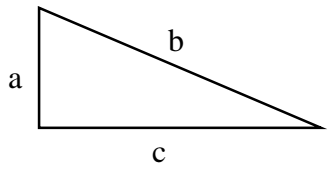

To calculate the perimeter, add up the lengths of all the sides.

Perimeter = a + b + c

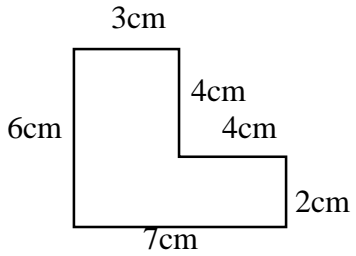

Example:

Find the perimeter of the shape given below.

P = 6cm + 7cm + 2cm + 4cm + 4cm + 3cm
= 26cm

Activity

1. Calculate the perimeter of the shapes given below.

a.

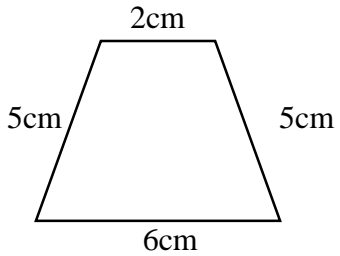

b.

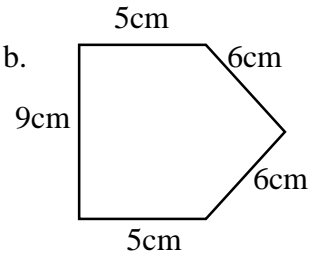

c.

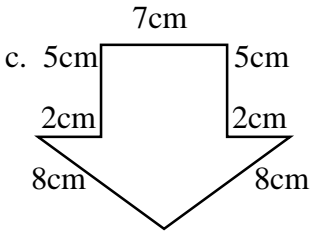

d.

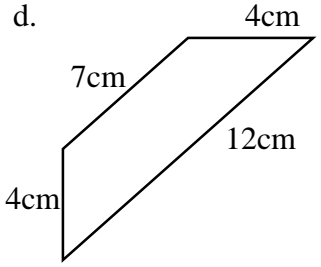

e.

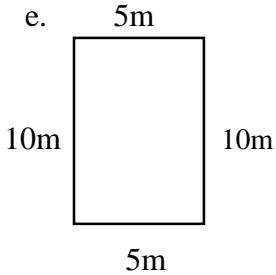

f.

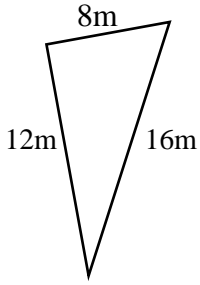