3037 NALOVO SANGAM SCHOOL

YEAR 7

MATHS

WORKSHEET 1

QUESTIONS

1. Two hundred and sixteen thousand, five hundred and nine written in numerals will be _____.

2. 451287 rounded off to the nearest hundreds would be _____.

3. Which of the following numbers is 10000 more than 38415?

4. The 5th square number is _____.

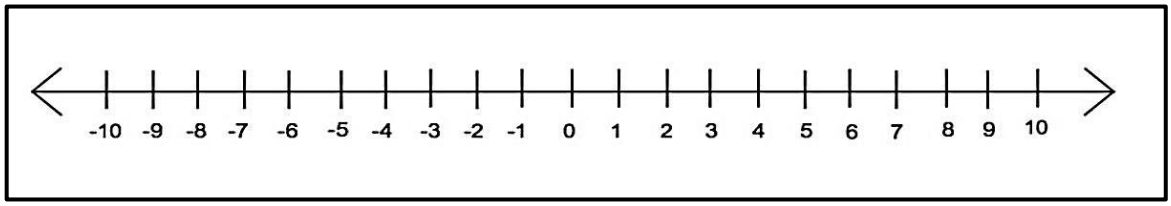

Use this number line to answer Questions 5 *and* 6.

5. Which of the following integers are listed in the correct ascending order?

6. On the number line given above, which integer comes before 5 and after -2?

7. lists the first five counting numbers?

8. Set X = { 2, 4, 6, 8 }. Set Y = { 1, 3, 4, 5, 6 }. The intersection of the above two sets is _____.

9. $\frac{15}{4}$ written as a mixed number would be:

10. ½ x ¾ =

11. (a) List the factors of 16.

(b) Which number is neither prime nor composite?

(c) -15 + 20 = ☐

(d) List down the members of Set B = {Two local fruits}.

(e) Find ¾ of a Litre.

(f) Calculate 4836 ÷ 12 =

(g) Express $\frac{7}{10}$ as a decimal.

(h) Solve: 304.25 – 187.98 =

(i) ½ + ¾ =

(j) Solve: -5 + -3 =

12. (a) 2½ + 3¾ =

(b) 900,000 + 73,000 + 5,800 + 100 + 57 =

13. (a) Arrange these integers in **descending** order.
(9, -9, 8, -8, 7, -7, 6)

(b) -16 + 25 =

14. Ashna bought the following items from a supermarket.

5 tins of fish at $3.95 a tin.
2 kg of potatoes at $2.75 a kg.

(a) How much did she spend altogether?

(b) What change will she receive from a $50.00 note?

15.

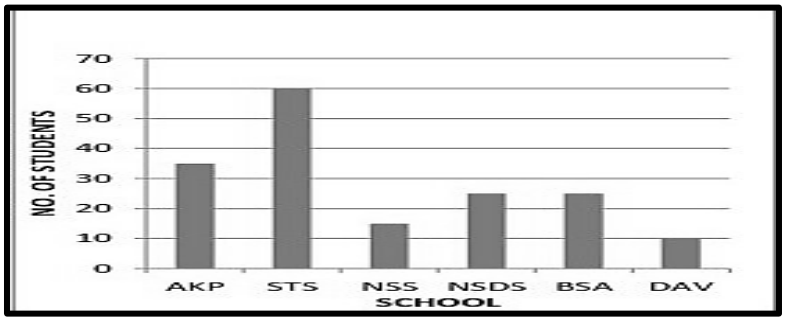

The graph below shows number of Year 6 students in six schools in Ba.

(a) How many students are there in AKP School?
(b) Which school has the highest number of students?
(c) What is the total number of students in the 6 schools?
(d) Calculate the average number of students per school.
(Round off your answer to the nearest whole number)

3037 NALOVO SANGAM SCHOOL

YEAR 7

ENGLISH

WORKSHEET 1

QUESTIONS

GRAMMAR

1. My sister is good _____ playing netball.
   A. in B. of C. with D. at

2. The boys _____ broken the window.
   A. will B. has C. would D. have

3. Navin always helps his parents at home. Every afternoon he _____ the animals.
   A. fed B. feed C. feeds D. feeding

4. Which word is wrongly spelt?
   A. devotion B. disaperae C. quarrel D. attitude

5. The firemen were able to put _____ the fire in Waimanu Street.
   A. on B. in C. out D. under

6. Many people avoid going _____ the policeman's house.
   A. pass B. passing C. past D. passed

7. Which one of these phrases is correct?
   A. a group of soap
   B. a herd of cattle
   C. a school of birds
   D. a crowd of fish

8. The children were delighted when _____ teacher told _____ that they could play computer games.
   A. there…… him…….
   B. that…….. they……
   C. they're……. their……..
   D. their……. them……..

9. Which one of the following words forms its opposite by using the prefix 'un'?
   A. familiar B. patient C. reader D. appear

10. The sun was / jammed with cars and trucks / and the road was / high in the sky.
The correct order of these words so that it forms a correct sentence is

A. 1, 2, 3, 4 B. 1, 4, 3, 2 C. 1, 4, 2, 3 D. 1, 2, 4, 3

DICTIONARY, LIBRARY AND MASS MEDIA 5 MARKS

Dictionary

Centre ('senter') **1.** The middle. *The shop is in the center of the town.* It is in a central position. 2. A place where people come for a special purpose eg. Medical Centre, shopping Centre.

Extract from *Modern English Junior Dictionary - 1987*

1. The word (**'senter')** in brackets beside the word **Centre** indicates the
A. pronunciation. B. meaning. C. parts of speech. D. tense.
2. How many meanings of the word **Centre** are given in the dictionary entry above?
A. 1 B. 2 C. 3 D. 4

Library

1. Who is an Author?

Mass Media

1. Name one weekly newspaper published in Fiji.
2. Give an disadvantage of radio.

USAGE

1. (Join the sentence using: **who**)
The girl was carrying a bag. She was our neighbor.

2. **Rewrite in direct speech**
Akash said that he won't come to athletics the next day.

3. **Rewrite in reported speech**
"My aunty will pay our bus fare," Raj told John.

4. **Rewrite the sentence given below correctly and put the correct punctuation marks where necessary.**
we won exclaimed aisake

5. (Join the sentences using: **too……..to……..**)
Vidhi was homesick. She could not stay with us in Kadavu.

LITERATURE NOVEL: *Making Good*

1. What kind of sickness was George suffering from?
2. What advice did doctor gave to Mac Bryde and George?
3. Descibe Captain Hill?
4. Describe the sad moment at end of chapter 2?

3037 NALOVO SANGAM SCHOOL

YEAR 7

HEALTHY LIVING

WORKSHEET 1

QUESTIONS

1. The circulatory system consists of the
   A. heart, brain and lungs C. heart, blood and blood vessels
   B. heart, chest and diaphragm D. heart, hormones and the lymph
2. _____ is used to describe the roles and expectations of males and females that are learned in the communities.
   A. sex C. equality
   B. gender D. roles
3. Physical changes common in both boys and girls are
   A. menstruation C. changes in body shape and
   B. growth of facial hair D. breast development
4. The blood cells that carry oxygen around the body are called the
   A. plasma C. red blood cells
   B. platelets D. white blood cells
5. The right atrium receives oxygen -poor blood from _____.
   A. heart C. all parts of the body
   B. lungs D. some parts of the body
6. An adult has about _____litres of blood.
   A. 1 C. 3
   B. 2 D. 5
7. The work of plasma is to
   A. protect the body C. manufacture food in the body
   B. transport food around the body D. carry water around the body
8. Spoken Pressure is also known as
   A. indirect pressure C. positive pressure
   B. negative pressure D. direct pressure
9. Best way to prevent ourselves from anaemia is _____
   A. eat balance meal C. eat junk foods
   B. drink beer D. share the toilet seat
10. When we are resting, our pulse is about
    A. 70 to 80 beats per minute C. 10 to 60 beats per minute
    B. 100 to 120 beats per minute D. 50 to 80 beats per minute

True or False

1. A person's heart is made up of fragile muscles.
2. For girls, physical changes usually start around 8 – 10 years.
3. Peer pressure is the feeling that someone of your own age is pushing you towards making a certain choice good or bad.
4. Arteries are tiny vessels where substances are exchanged between the blood and the body cell.
5. Skipping school for fun is an example of spoken peer pressure.

Section B: Short Answer Questions

1a. How does blood travels around the human body?

b. State a function of ventricles?

2a**.** Describe how can we feel the pulse in our bodies?

b. Why does our pulse rate increase as we move about?

3a. Name the three types of peer pressure?

b. List three examples of negative peer pressure you have witnessed in your school?

4a. Write down two (2) physical changes that occurs in girls?

b. Why adults feel more sensitive as they grow up?

c. Write down two ways you can be safe from failure in school?

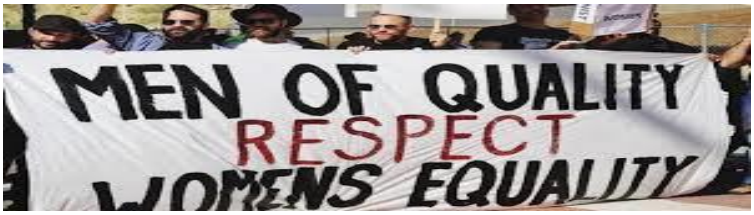

Study the picture given below and answer the following questions

1. Define gender equality?

2. Write down two (2) role that your father play in your family?

3. In your own words describe what does the above statement means?

3037 NALOVO SANGAM SCHOOL

YEAR 7

SOCIAL SCIENCE

WORKSHEET 1

QUESTIONS

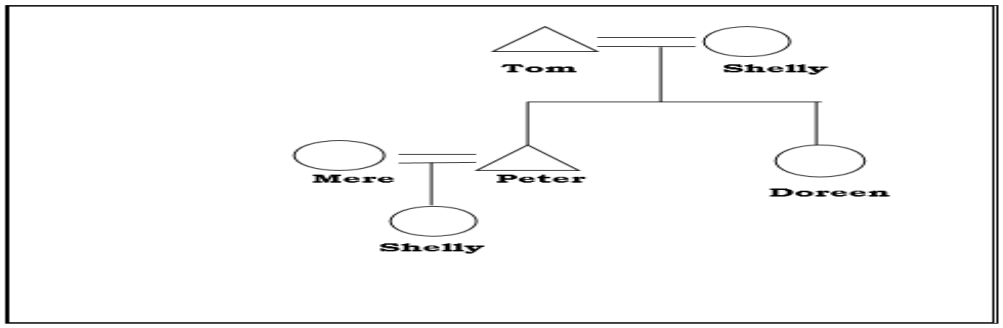

Use the diagram given below and your knowledge to answer Questions 1 - 5.

1. The symbol = represents

A. related to. B. married to.
C. joined from. D. descended from.

2. Doreen is Tom's

A. daughter. B. sister in law.
C. daughter in law. D. granddaughter.

3. Shelly belongs to the _____ generation.

A. first B. second
C. third D. fourth

4. The family shown above is an example of

A. extended family B. nuclear family
C. small family D. big family

5. How many granddaughters does Tom and Shelly have?

A. 1 B. 2
C. 3 D. 4

6. An example of formal group would be _____

A. Scouts club B. Choir in church
C. Farmers club D. punishment

7. Vanuatu and Fiji belongs to _____ group.

A. Polynesia B. Micronesia
C. Melanesia D. Lapita

8.

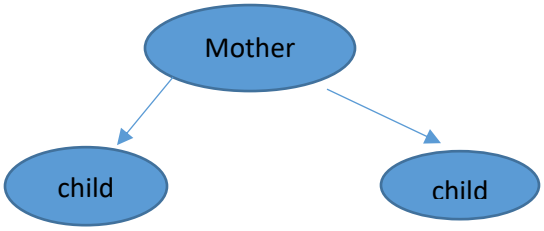

The illustration above is an example of _____ family.

A. extended B. nuclear

C. single D. common

9. In which year indentured Indians came to Fiji _____

A. 1879 B. 1920

C. 1877 D. 1987

10. Which of the following countries belongs to Melanesian group of Islands

A. Cook Islands and Niue. B. Nauru and Kiribati.

C. Tokelau and Tuvalu. D. New Caledonia and Solomon Islands.

LABELLING

Name the country's flag shown and write which Pacific Island group does it belong to.

Flag	Country	Melanesia/ Polynesia/ Micronesia
	1.	2.
	3.	4.
	5.	6.
	7.	8.
	9.	10.

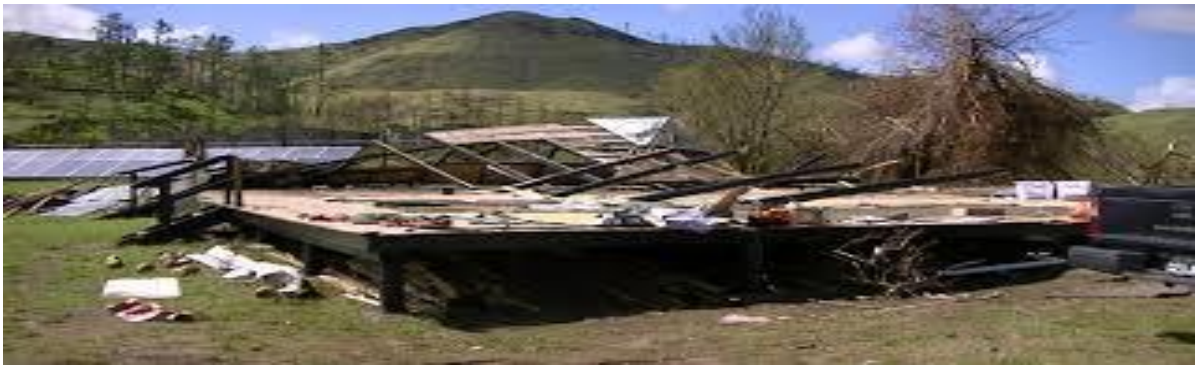

RESOURCE INTERPRETATION

I. Briefly explain the 2 advantages and 2 disadvantages of people preparing themselves to climate change.

II. Write down 3 common causes of climate change in the Pacific?

III. List 3 effects of climate change on our environment?

3037 NALOVO SANGAM SCHOOL

YEAR 7

BASIC SCIENCE

WORKSHEET 1

QUESTIONS

1. A science laboratory should have _____ for putting out fire.
   A. sink B. first aid kit
   C. fire extinguisher D. bag racks
2. The tongue is very strong, muscular and sense organ of
   A. smell. B. see.
   C. taste. D. hear.
3. Human beings use their five senses to experience the world around them. Which sense organ do we use to see the things around us?
   A. Ears. B. Eyes.
   C. Nose. D. Skin.
4.

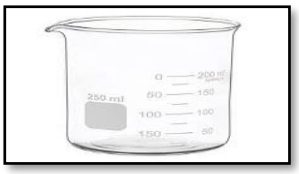

The science equipment shown in the diagram is called a
   A. Funnel B. Tripod
   C. Burner D. Beaker

5. Wear safety _____ whenever you are heating materials and using chemicals or glassware.
   A. goggles B. belt
   C. tape D. pin
6. Burnt areas should be placed under _____ running water until the stinging ceases.
   A. hot B. cold
   C. warm D. boiling
7. Whose responsibility is safety in a laboratory?
   A. Only students. B. Only the teacher.
   C. Only the parents. D. All students and the teacher.
8. There are _____ forms of taste buds on the surface of the tongue.
   A. four B. three
   C. two D. five
9. Why it is dangerous to taste chemicals in the Science class?
   A. They can be poisonous. B. They are tasteless.
   C. They can be tasty. D. They can be delicious.

10. Which of the following represents corrosive?

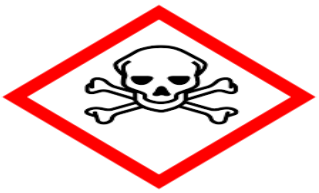

A.

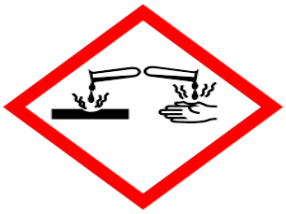

B.

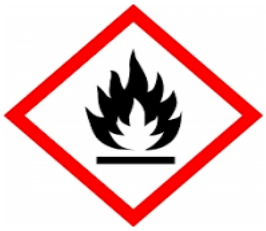

C.

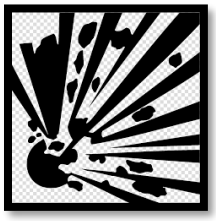

D.

PART A: TRUE OR FALSE

1.	All cupboards in a lab should be labelled.	
2.	A sand bucket can be found in a laboratory.	
3.	Students are allowed to touch hot glassware in a laboratory.	
4.	Students can mix all the chemicals during an experiment.	

PART B: MATCHING

LIST A

1. Pyrex or Kimax
2. Flammable
3. Sweet, sour, bitter, salty
4. Swallowed chemicals

LIST B

A. forms of taste buds.
B. drink lots of water.
C. cannot easily catch fire.
D. heat-resistant glassware.
E. can easily catch fire.

LIST A	1.	2.	3.	4.
LIST B				

PART C: FILL IN THE BLANKS

Fill in the blanks using words from the Word List given below.

Word List
spatula dropper kill see hear

1. Toxic materials can _____ us, even taken in small quantity.

2. A _____ spoon is used to transfer dry chemicals from a bottle to a container.

3. Eyesight gives us the ability to _____ things.

PART D: LABELLING

Label the diagrams of science equipment using words from the list provided.

i) **ii)** **iii)** **iv)**

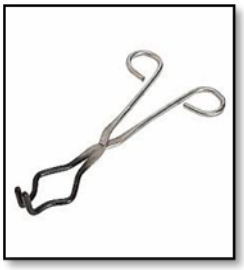

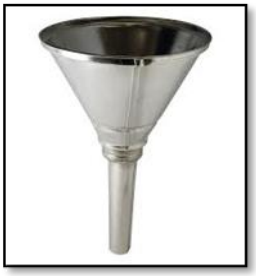

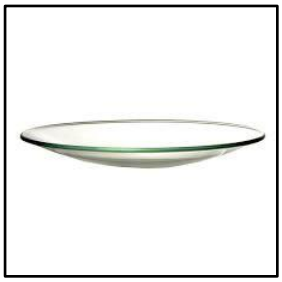

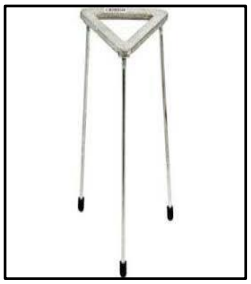

i) _____

ii) _____

iii) _____

iv) _____

Word List
Dropper
Funnel
Beaker
Tripod Stand
Tongs
Watch Glass

3037 NALOVO SANGAM SCHOOL

YEAR 7

VERNACULAR

WORKSHEET 1

QUESTIONS

बोधन –Comprehension

किसी देश में बच्चू नाम का एक आदमी रहता था । वह बहुत स्वार्थी था । लोगों को तकलीफ पहुँचाने में ही वह अपनी बड़ाई समइता था ।

एक दिन वह अपने एक मित्र से मिलने दूसरे गाँव की ओर चल पड़ा । उसके पास कुछ दिनों का भोजन था और एक बत्ती । चलते चलते जब अंधेरा हो गया तब बत्ती जलाई और चलता गया ।

इतने में दो आदमी जो उसी गाँव जा रहे थे,उसके पीछे चलने लगे ।जब बच्चू नत देखा कि दो आदमी उसकी बत्ती से फायदा उठा रहे हैं तो वह जल उठा और तेजी के साथ चलना शुरू कर दिया । दोनों आदमियों ने भी रफतार कुछ तेज कर दी ।

बच्चू बार बार यही सोचता रहा "बत्ती मेरी और फायदा उठा रहे हैं ए दोनों ।" ऐसा सोचते – सोचते उस ने जल्दी से बत्ती बुझा दी और अंधेरे में चलने लगा ।

रात काफी अंधेरी थी और रास्ता दिखाई न देता था । थोड़ी ही देर बाद उन दोनों आदमियो ने पास ही किसी के चिल्लाने की आवाज़ सुनी । नज़दीक जाने पर उन्हें मालूम हूआ कि बच्चू एक गड़ृढे में पड़ा चिल्ला रहा है ।बड़ी कोशिश करके अन दोनों ने उसे गडढे से बाहर निकाला । वह ज़ख्मी हो गया था और बत्ती टूट गई थी । उन दोनों ने असे अपने पास से पानी पिलाया और एक डाक्टर के पास ले गए ।

जब बच्चू को कुछ आराम हुआ तब दोनों में से एक ने कहा ,"भाई बच्चू अब हम आगे बढ़ना चाहते हैं ।" बच्चू ने कहा मैं बड़ा नीच आदमी हूँ ।मैं अपने किए का फल पा गया हूँ । मैंने कितना बुरा बर्ताव किया था परन्तु आप ने मेरे साथ ऐसी भलाई की है जिसे मैं कभी नफीं भूलूँगा । "
दोनों में से एक ने कहा, "नहीं भाई हम लोगों ने कोई विशेष भलाई नही की है –केवल फर्ज़ निभाया है ।"

बच्चू बोला ,"मेरे मित्र आप की इस भलाई ने मेरी आँखे खोल दी है । मैं अपने बुरे बर्ताव के लिए आप दोनों से क्षमा चाहता हूँ ।"

1.बच्चू कैसा आदमी था ?

क अच्छा ख दयालू

ग स्वार्थी घ मिलनसार

2.बच्चू कहाँ जा रहा था जब रास्ते मे दो और लोग उस के साथ हो गए ?

क शहर ख गाँव

ग बाजार घ डाक-घर

3.बच्चू किस से मिलने अपने घर से चला ?

क माँ से ख बेटा से

ग मित्र से घ दो आदमियों से

4.उसने बत्ती क्यों जला रखी थी ?

क सबेरा हो गया था ख वह रास्ता भूल गया था

ग वह डर गया था घ अंधेरा हो गया

5.जब बच्चू ने देखा कि दो आदमी उस के पीछे पीछे चल रहे हैं तो उसने क्या किया ?

क वह तेजी से चलने लगा ख पेड़ के नीचे आराम करने लगा

ग धीरे धीरे चलना शुरू कर दिया घ उँची आवाज में गीत गाने लगा

6."……बत्ती तो वैसे ही जलती रहेगी चाह हम रहे या न रहे---------।"

यह किस ने कहा है ?

क बच्चू के बड़े भाई ने ख बच्चू के दोस्तों ने

ग दोनों में से एक आदमी ने घ गाँ के मुखिया ने

7.पंक्ति 12 में आए हुए अधिक शब्द का अर्थ है ----------

क कुछ ख ज्यादा

ग कम घ थोड़ा

8.किस कारण से बच्चू ने बत्ती बुझा दी ? वह सोचता था कि --------

क दोनों आदमी उसकी बत्ती तोड़ना चाहते थे । ख उसकी बत्ती छीनना चाहते थे ।

ग दोनों आदमी उसकी बत्ती से फायदा उठा रहे थे । घ अपुनी बत्ती किसी को देना चाहता था

व्याकरण और प्रयोग

1 हमारे सुन्दर देश फीजी में कई ---------- है ।

क नदी ख नदियाँ

ग नदिये घ नदियों

2.पुलीस ने चोर को ---------- ।

क पकड़ ख पकड़े

ग पकड़ा घ पकड़ी

3.कल यहाँ एक सभा ---------- ।

क होगा ख होगी

ग होगीं घ होगें

4.बच्चे सड़क पर ---------- हैं ।

क खेल ख खेलता

ग खेलती घ खेलते

5.नाक में दम करना, इस मुहावरे का सही अर्थ क्या है?

क चोरी करना ख तंग करना

ग नाक पर मारना घ नाक में चोट लगना

उ नीचे दिए गए शब्द सही क्रम में नही है ।उन्हें सही क्रम में अपनी उत्तर पुस्तिका में लिखिए ।

संसार पड़ता अच्छा करना

उ क्रिया के सही रूप से रिक्त स्थानों की पूर्ति कीजिए । सही जवाब को अपनी उत्तर-पुस्तिका में लिखिए ।

1.मेरी दोनों --------- में दर्द है । (आँख)

2.शीला ने कुछ ---------- बनाई । (रोटी)

Name of School: Nalovo Sangam School

Year : 7

Subject :VEIKA VAKAVITI

Worksheet # : 1

Na veika vakaviti

1. Wirina na matanivolasau ni taro ko sa digitaka ena vola ni sau ni taro.

1. Na I yaya vakaviti cava e dau maroroi kina na bulagi?

A. vetaki B. tauga

C. lalakai D.tanoa

2. Ni tini na I kovu vakalolo e tautauvata ni dua na

A. niu B. wai

C. sasa D. rara

3. Na qoli ka vakayagataki kina na liga e na tobo ika e vakatokai me

A.buburu B.cocoka

C.tuva moka D.yavirau

4. Nai vakavinavinakani vakayagataki ni waqa e vakatokai me

A.i qiso B. I lago

C. I tago D. I tutu

5. Ni dua e lesavi e cudruvi mai vua na

A. turaga B. qasenivuli

C.tuakana D.tamana

6.Ni sa melo na soko e kenai balebale ni sa

A. oti na soko B.vakarau taucoko nayaya ni soko

C.daro D.sega na soko

7. Ni bota I Rana vanua e vakaraitaka ni sa

A.mataka caca B. yakavi

C.sigalevu tutu D.bogi levu

8. Nai yau vaka Viti cava e ratou kilai kina na turaga ni Wai mai Nadroga?

A. na masi B. na masima

C. na dari D. na kuro

9. Na Matanikutu ei cavuti vakaturaga ni vanua ko _____

A. Macuata B. Cakaudrove

C. Lau D.Naitasiri

10. Ni da vakanamata tu kina Vualiku e da na vakanadaku tu ki na _____

A. Tokalau B. Ceva

C. Ra D. Tokalau Cevaceva

(ii) Veisa taka mada na veivosa ena Wasewase I kei na kedra I vakamacala ena Wasewase II. Vola na matanivola ko sa digitaka ena vanua sa lalakoto e na vola ni sau ni taro.

Wasewase I	Matanivola	**Wasewase II**
1. I tauga		A. Drua
2. vakamalolo		B. I qiriqiri ni lali
3. daunilali		C. matai ena qiri lali
4. vakotokoto		D. dua na Mataqali meke
5. waqa ni Viti		E. lili kina na bulago