3055 BA SANGAM COLLEGE

PH: 6674003/9264117 E-mail: basangam@connect.com.fj

LESSON NOTES

School: Ba Sangam College **Year/Level: 12** **Name:**

Subject: Applied technology **Week 7** **Year:**

Parts of drawer

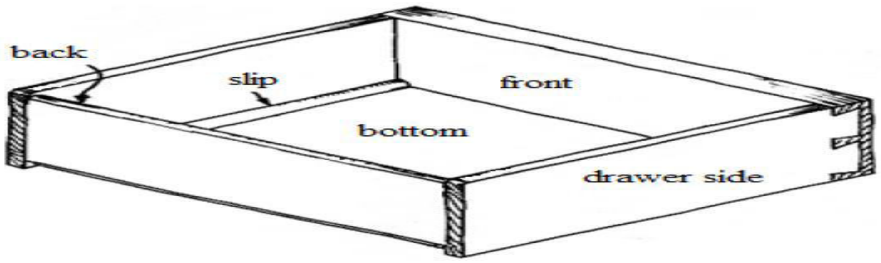

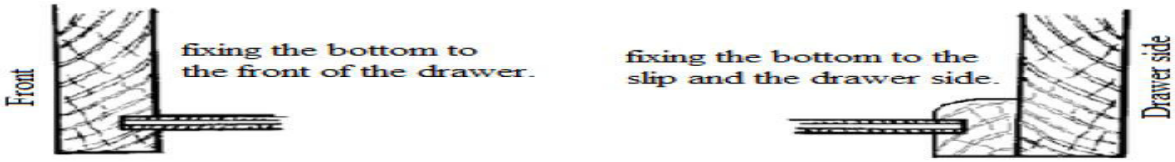

Bolts and hooks

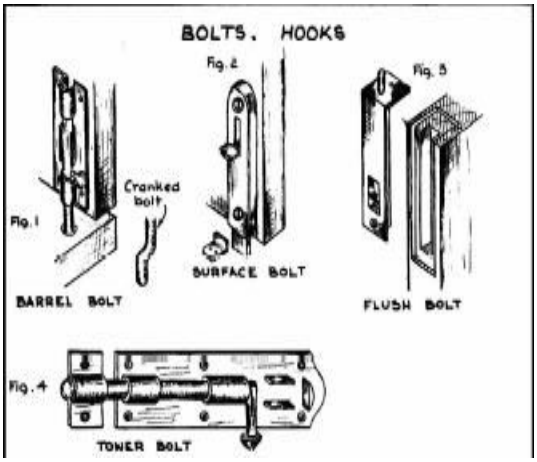

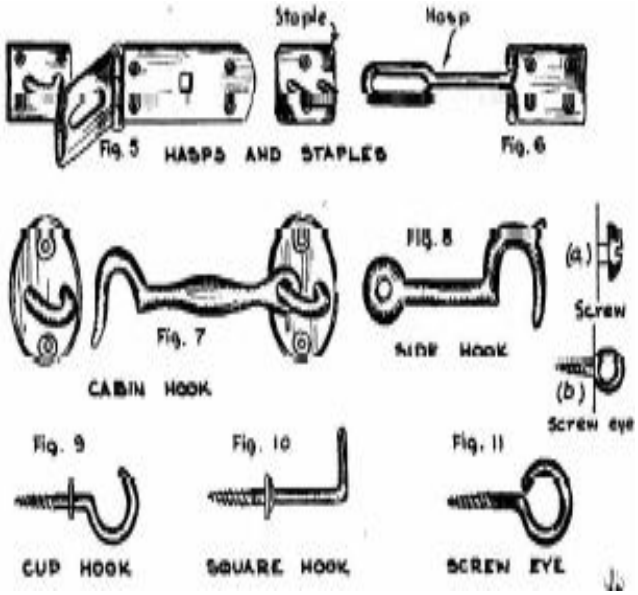

QUESTIONS
CATCHES, BOLTS, HOOKS, STAYS, BRACKETS AND CASTORS

(i) Identify and Name the following hardware items. **(2marks)**

(i)	(ii)	(iii)	(iv)
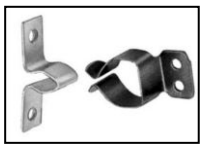	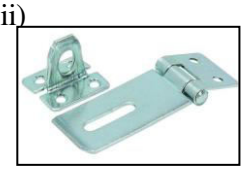	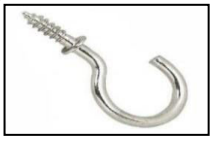	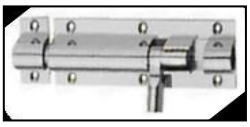

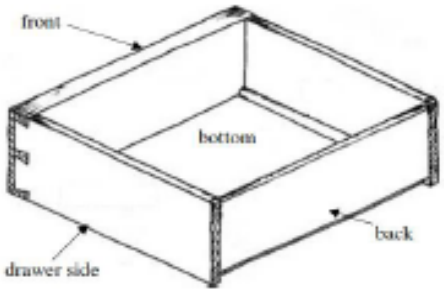

Study the diagram of a drawer and answer the questions which follow.

(i) Name the joint between the front and side of the drawer. (½ mark)
(ii) Show with the help of the sketch, how the bottom is fixed to the drawer side (1 mark)
(iii) Name another alternative joint that can be used in the corner of the drawer.(1 mark)