1628 LABASA SANGAM PRIMARY SCHOOL

YEAR: 3

HEALTH SCIENCE

WORKSHEET: 8

Total Marks: _____ / 20

Section A: Fill In the Blanks [6 marks]

Choose the correct word to complete the statements below.

tools	classroom	strong	swim	rules	strangers

1. Learn to _____ to be safe in the water.

2. Follow all game _____.

3. No playing in the _____.

4. Clean the tools _____ after use.

5. You need to be _____ if you are lost.

6. Never talk to _____.

Section B: True or False [10 marks]

Choose and write the correct word from the box to complete the statements below.

1.Keep the play the area clean and safe. _____

2. Play on the way to school. _____

3.Take care of all school properties. _____

4.Swim soon afer having a meal. _____

5.Walk when travelling by bus. _____

6.If you are lost in town, look for a policeman or a security gueard to help. _____

7. Do not follow the game rules. _____

8. Handle and carry tools safely. _____

9. Go Swimming alone. _____

10. Wait for your turn. _____

Section D: Read, draw and color.[4 marks]

A safe playground
A Policeman

1628 LABASA SANGAM PRIMARY SCHOOL

YEAR: 3

MATHEMATICS

WORKSHEET: 8

<u>Total Marks:</u> _____ / 20

	SECTION A: MULTIPLE CHOICE (6marks) **Cirle the letter with the correct answer.**		
	QUESTION	**WORKING**	**ANSWER**
1.	**How many months are there in a year?** A. 5 B. 7 C. 12 D. 28		
2.	**What can use steps or pace to measure** **A. water bottle B. classroom** **C. book D. spoon**		
3.	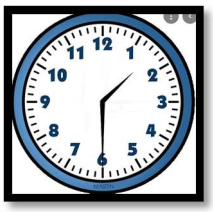 **What is the time shown on the clockface?** A. 12 o'clock B. Quarter past 2 C. 2 o'clock D. Half past 1		
4.	**1m = ___ cm** A. 1 B. 10 C.100 D. 1000		
5.	**Leap year ccomes in every _____ years.** **A. 5 B. 6** **C. 9 D. 4**		
6.	**2x6 =** **A. 6 + 2 B. 6 + 6 + 6** **C. 6 + 6 D. 2 + 6 + 6**		

SECTION B: WORK THESE OUT (14 marks)			
	QUESTION	**WORKING**	**ANSWER**
7.	**2x 4= _____**		**(1m)**
8.	**Add: $ 3.74** **+$ 5. 02** ☐		**$___ . ___** **(1marks)**
9.	**What is the time shown on the clockface below** 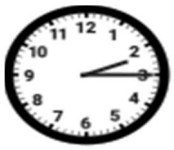 a. 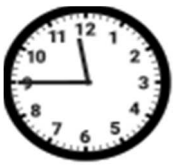 b.		**a._____** **b._____** **(2marks)**
10.	**What is the last month of the year?**		**(1 mark)**
11.	**What is the total amount of coins?** **a.** 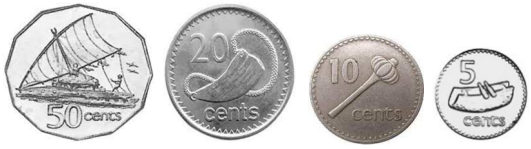 **b.** 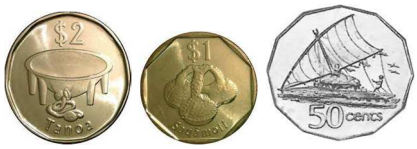		**a. _____** **b. _____** **(4 marks)**
12.	Tevita planted 256 dalo plants in January and 374 in March .How many dalo plants did he plant altogether?		**(2 marks)**
13.	Sima has 20 apples. She gave 7 apples to her friends. How many apples are left?		**(2 marks)**
14.	753 - 528 ☐		**(1 mark)**

1628 LABASA SANGAM PRIMARY SCHOOL

YEAR: 3

HINDI

WORKSHEET: 8

Total Marks:___/20

(क) इन शब्दों का पुलिंग शब्द चुनकर लिखो । (5 marks)

१. चुहिया	•	• ----------	बैल
२. मुर्गी	•	• ----------	मोर
३. मोरनी	•	• ----------	आदमी
४. औरत	•	• ----------	चूहा
५. गाय	•	• ----------	मुर्गा

(ख) विलोम शब्द (5 marks)

इन्हें मिलाइए ।

यहाँ	•	• पीछे
ऊपर	•	• वहाँ
हँसना	•	• गया
आगे	•	• नीचे
आया	•	• रोना

(ग) सही जवाब के नीचे लकीर बनाइए । (5 marks)

१. माँ कपडे धो (रही / रहा) है।

२. कुर्सी टूट (गई / गया)।

३. लडका (रोता / रोती) है।

४. हवा चल (रही / रहा) है।

५. (मेरा / मेरी) नाम रमन है ।

(घ) पर्यायवाची शब्द (similar words) (5 marks)

इन्हें मिलाइए ।

पानी •	• स्त्री
हवा •	• धन
भोजन •	• जल
औरत •	• वायु
पैसा •	• खाना

1628 LABASA SANGAM PRIMARY SCHOOL

YEAR: 3

NA VOSA VAKA VITI

WORKSHEET: 8

Levu Ni Maka: / 20

Wasewase A: Wirina o koya e duidui ka vola na cava e duidui kina [5 na maka]

1. duna ura tovuto - _____

2. Ratu Losalini Adi - _____

3. bele maqo kaveti- _____

4. uto dalo ota- _____

5. Vukelulu Okosita Moniti- _____

Wasewase B: Buli Yatuvosa [3 na maka]

Bulia mai e dua na yatuvosa ka me tiko kina na vosa ogo:

1. loloma - _____

2. wilivola- _____

3. lako- _____

Wasewase C: *Digitaki Vosa* [5 na maka]

gonedau	mataisau	bure	Vukelulu	Okosita

1. dau sivisivi- _____

2. Yaca ni siga- _____

3. dau qoli- _____

4. Yaca ni vula- _____

5. 10 na iwau- sa dua na _____

Wasewase D: Tuva Vosa [2 na maka]

Tuvana vakadodonu na veimala ni vosa oqo mo bulia kina e dua na yatuvosa vinaka.

1. marau / koya,/ raici/ Au a/ niu

_____

2. dau / gone / ko / Seru./ E / qito

_____

Wasewase E: Vosa Veibasai [5 na maka]

Veisataka mai vakadodonu.

A	**B**
1. qaqa ___	A. rarawa
2. davo ____	B. duri
3. katoa ____	C. druka
4. sukusukura ____	D. drava
5. marau ___	E. vakataubutubutu

1628 LABASA SANGAM PRIMARY SCHOOL

YEAR: 3

ENGLISH

WORKSHEET: 8

Total Marks: **/ 20**

Section A: Comprehension [5 marks]

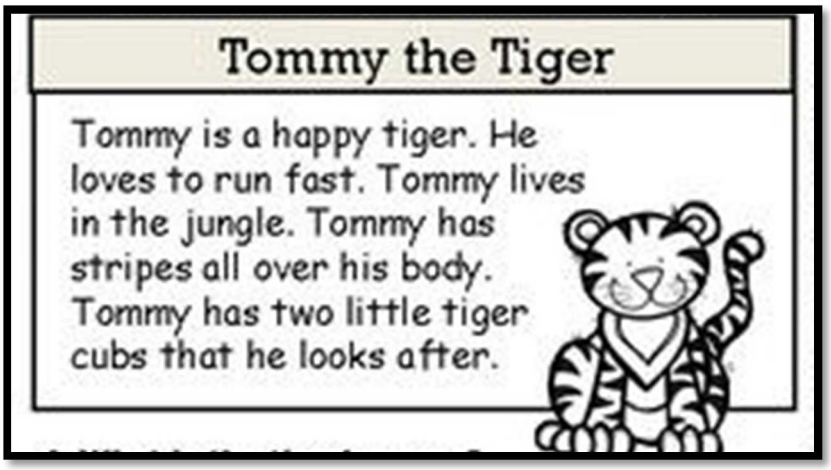

Read the story and answer the questions that follow.

1. What is the tigers name?

A. Tommy B. Tony C. Tito

2. What is the tiger like?

A. sad B. happy C. tired

3. How many cubs does he have?

A. one B. two C. three

4. What does he have on his body?

A. insects B. paint C. stripes

5. Where does he live?

A.in the jungle B. at the park C. in the school

Section B: Grammar [5 marks]

Circle the correct answer.

1. I bought _____ apple for my mum

A. the B. an C. a D. two

2. We saw a _____ of birds.

A. flock B. crew C. herd D. school

3. Sam is a tall boy.

The adjective in the above sentence is

A. Sam B. is C. tall D. boy

4. The plural form of the word party is_____

A. part B. parties C. partied D. partying

5. The past tense of the word sleep is _____.

A. asleep B. awake C. sleeping D. slept

Section C: Putting Words in Order [2 marks]

1. coming/ I / school /like / to : _____

2. respect/ We/ everyone / must : _____

Section D: Proper Nouns , Verbs and Nouns[5 marks]

Classify the following words correctly.

went	Labasa	basket	August	school

Proper Noun	Noun	Verb

Section E: Confusing Pairs [3 marks]

Choose the correct word and write it in the spaces provided.

1. I _____ in Tuatua. [live / leave]

2. My brother will _____ a gift for me. [by / buy]

3. I can _____ a dog. [sea/ see]

1628 LABASA SANGAM PRIMARY SCHOOL

YEAR: 3

SOCIAL STUDIES

WORKSHEET: 8

Total Marks: **/ 20**

Section A: Multiple Choice [5 marks]

1. Diwali is the festival of _____

A. colours B. lights C. birth of Jesus D. death of Jesus

2. People that I live with are my_____

A. enemies B. friends C. family members D. classmates

3. Which of the following is an artifact for the I taukei?

A. Lota B.mussala C. pooja thali D. masi

4. At home everyone must _____ each other.

A. help B. fight C. quarrel D. hate

5. A _____ is a place where a person or a household live in.

A. family B. home C. park D. temple

Section B: True or False [5 marks]

Read the statements below and write down if it is True or False.

1. Holy Bible is a religious book. _____

2. Teachers, parents and elders teach us good values. _____

3. Artifacts are man- made objects. _____

4. We should not help at home. _____

5. Our religion helps us to be a better person. _____

Section C: Fill In the Blanks [5 marks]

Choose the correct word to complete the statements below.

totems	tasbee	rules	disposed	Pooja thali

1. The _____ is an artifact for the Hindu religion.

2. A _____ is a prayer necklace for the Muslims.

3. All rubbish must be _____ off properly.

4. _____ are sacred objects or symbols that serves as an emblem of people.

5. We should respect and follow all the rules.

Section D: Picture Study [5 marks]

Label the pictures shown below

Maori totem	**Indian food**	**family**	**tanoa**	**Tabua**

1. 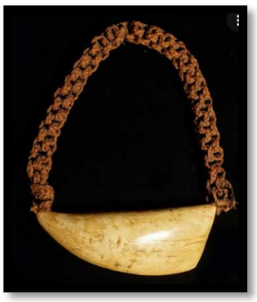 _____

2. 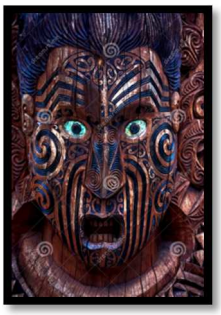 _____

3. 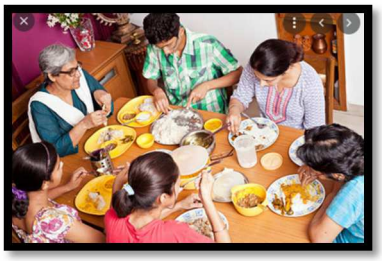 _____

4. 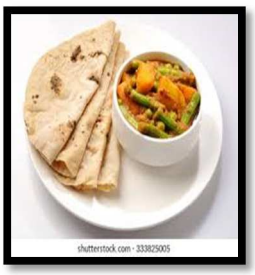 _____

5. 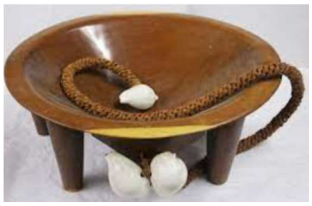 _____

1628 LABASA SANGAM PRIMARY SCHOOL

YEAR: 3

ELEMENTARY SCIENCE

WORKSHEET: 8

Total Marks: / 20

Section A: Multiple Choice [5 marks]

1. Which of the following is a natural material?

A. shoes B. dress C. leaves D. bottle

2. This material is stretchable.

A. glass B. wood C. metal D. rubber band

3. Grasses and _____ decompose and can be used as manure in the garden

A. leaves B. plastic C. glass D. raincoat

4. Which of the following is an example of permanent change?

A. melting ice B. cooking rice C. melting butter D. boiling water

5. _____ is easily available but very expensive.

A. fossil fuel B. hydro power C. solar power D. ocean surface waves

Section B: True or False [5 marks]

Read the statements below and write down if it is True or False.

1.Temporary change is a reversible change. _____

2.Man- made materials are made in factories. _____

3.A baby crying is an example of sound energy. _____

4.The wind provides energy in the form of solar power. _____

5. Louvers are made of glass . _____

Section C: Fill In the Blanks [5 marks]

Choose the correct word to complete the statements below.

energy	kerosene	PVC	Man - made	plastic

1. _____ materials are also called synthetic materials.

2. The ability to do work is called _____.

3. _____ can easily be folded.

4. An example of fossil fuel is _____

5. _____ are examples of hard plastics that cannot be burnt easily

Section D: Read and Draw [5 marks]

2 natural materials	**2 man- made materials**	**A wind mill**