NADI SANGAM SCHOOL

WEEKLY HOME STUDY PACKAGE #14

SOLUTIONS

YEAR 5

11/10/21- 15/10/21

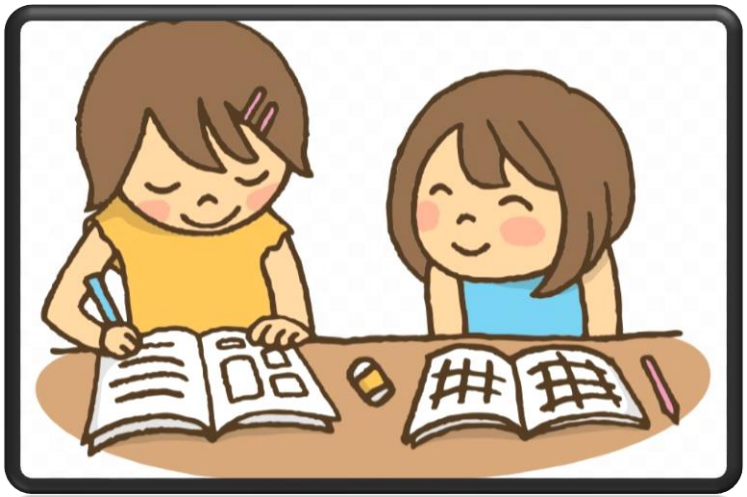

1076 NADI SANGAM SCHOOL

YEAR 5

MATH

WEEKLY HOME STUDY PACKAGE #14- SOLUTIONS

1. Identify the pattern and write the next four numbers.

(a.) 30,25, **20**,**15**, **10**, **5** }

-5. This is a minus 5 pattern.

(b.) {3, 6, 12, 24,**48**, **96**, **192**,**384**, …}

x2. This is a x two pattern

(c.) {2, 4, 6, 8, 10, 12, **14**,**16**,**18**,**20**, …}

+2. This is +2 pattern

(d.) {7, 14, 21, 28, **35**, **42**,**49**,**56**,…}

+7. This is a plus 7 pattern

Identify and write down the pattern

A. {3, 7, 11, 15…}

n+4

B. {5, 11, 17, 23…}

n+6

C. {10, 20, 30, 40…}

n+10

D. {2, 20, 38, 56…}

n+18

Use the rule 2n + 1 to find the following terms or elements:

A. 9th

2 (9) +1= 19

B.15th

2(15) +1= 31

1076 NADI SANGAM SCHOOL

YEAR 5

ENGLISH

WEEKLY HOME STUDY PACKAGE #14- SOLUTIONS

able, ent, ly, less, -er, un,

A. Using the words from the list, fill in the blank spaces and indicate whether it is a prefix or a suffix. (some answers may be used more than once).
An example is done for you in number 1.

Suffix or Prefix

1. cheer	**cheerful**	**suffix**
2. happy-	**unhappy**	**prefix**
3. complete	**completely**	**suffix**
4. tie	**untie**	**prefix**
5. break	**breakable**	**suffix**
6. fear-	**fearless**	**suffix**
7. differ	**different**	**suffix**

B. **Supplementary Activity**

Fill in the blanks with the words from the word list. **(Some words maybe used more than once)**

hand, a, important, South, bunch, tells, used, the, is,

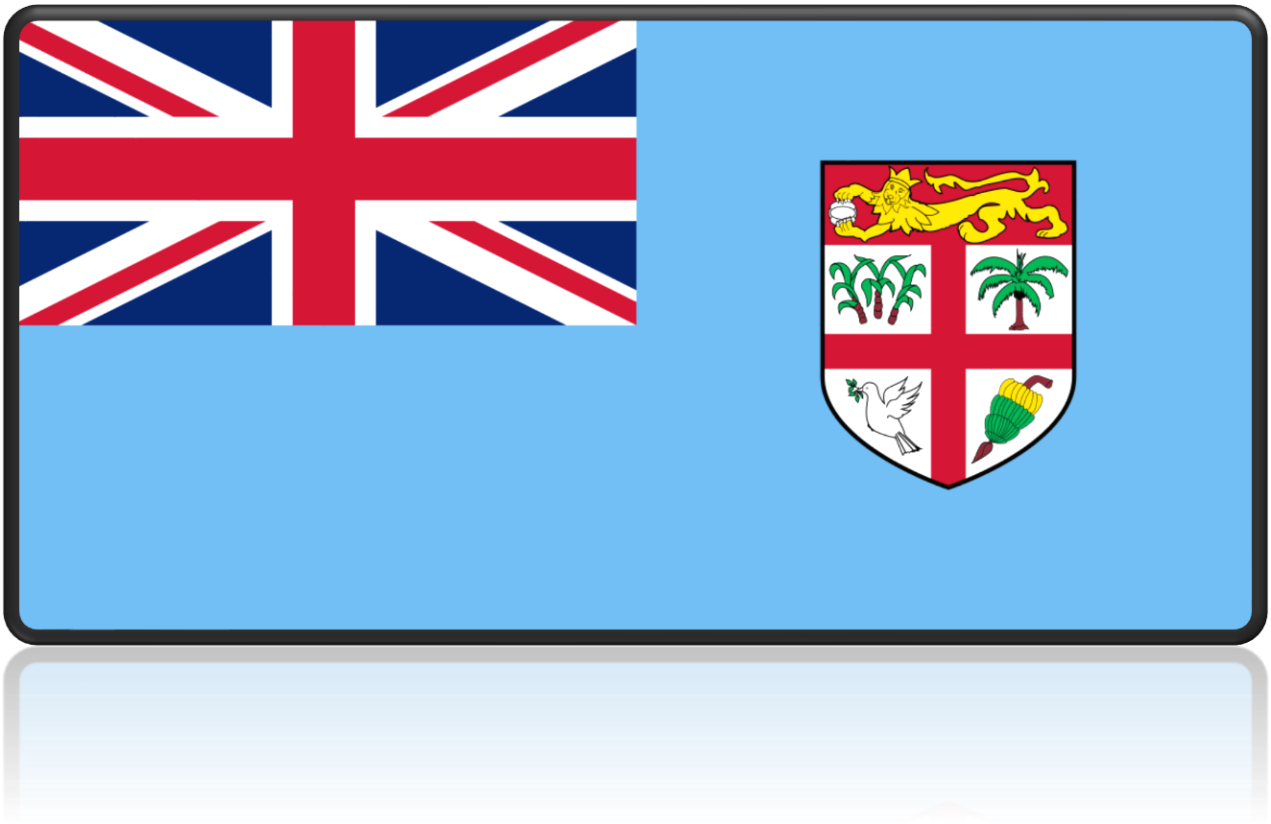

The Fiji Flag

Fiji has **a** beautiful flag. It has a light blue background, which reminds us that Fiji is in **South** Pacific. In the top left hand corner is **the** flag of the United Kingdom(England, Scotland, Wales and Ireland). This reminds us that Fiji **used** to be a colony of the United Kingdom.

Also, there is a shield on the right-**hand** side of the flag. At the top of the shield **is** a golden lion, holding a coconut. On **the** four panels of the shield is sugar cane, a coconut palm tree, a **bunch** of bananas and a white dove of peace. The first three things **tells** the world about the three items that are **important** to Fiji. The cross of Saint George, a famous English warrior, separates the four panels.

Draw the flag of Fiji in your English activity book and colour the diagram well.

1076 NADI SANGAM PRIMARY SCHOOL

YEAR 5

SOCIAL STUDIES

WEEKLY HOME STUDY PACKAGE # 14- SOLUTIONS

Answer the following questions:

1. List one unfriendly use of land.
   - Slash and burn method
   - Bulldozing
   - Spraying chemicals
   - Deforestation

2. List one friendly use of land.
   - Weeding and clearing land.
   - Multi- cropping
   - Doing agroforestry
   - Doing contour farming
   - Doing terrace farming
   - Organic farming
   - Afforestation

3. Define the following terms:
   a. Afforestation- planting of trees.

   b. Deforestation- cutting down of trees.

   c. Agroforestry- planting crops in between tall trees.

4. Draw and color the following:

   a.

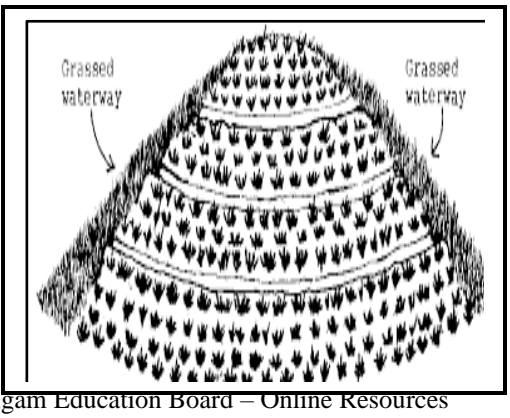

Contour Farming

   b.

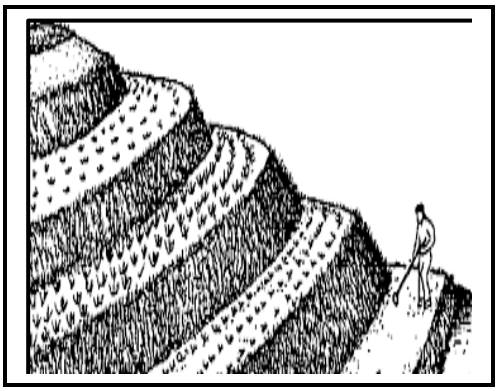

Terrace farming

1076 NADI SANGAM SCHOOL

YEAR 5

ELEMENTARY SCIENCE

WEEKLY HOME STUDY PACKAGE # 14- SOLUTIONS

Answer the questions given below:

1. List 3 things that a simple circuit requires.
   Battery, Wire, Bulb

2. Where do we usually find simple circuits?
   Torch, Door bell

Circle the correct answer:

1. In a series circuit, the components are all connected _____.

   A. side by side end to end C. to the cell

2. In a parallel circuit, the components are all connected _____.
   side by side B. end to end C. to the cell

3. An opening _____ the circuits.
   breaks B. makes C. heats

4. The _____ pushes the current around the circuit.
   A. lamp B. switch battery/ cell

Draw the following circuits:

1.

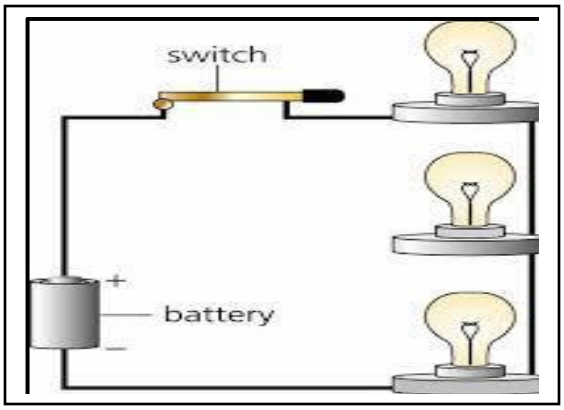

Series circuit

2.

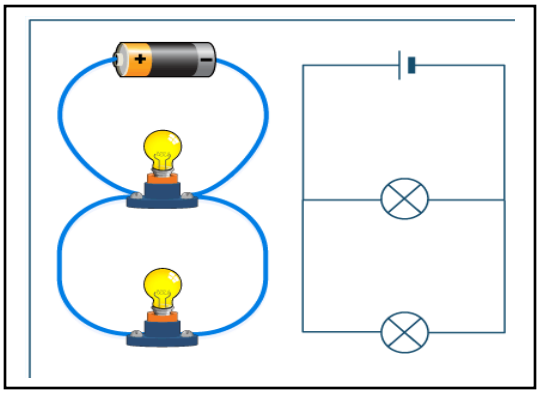

Parallel circuit

1076 NADI SANGAM PRIMARYSCHOOL

YEAR 5

HEALTHY LIVING

WEEKLY HOME STUDY PACKAGE # 14- SOLUTIONS

Answer the following questions:

1. Write the functions of the following teeth:
   a. Incisors- is used to cut food.

   b. Canine- is used for tearing food.

   c. Molars- is used for grinding and chewing food.

   d. Premolars- is used for crushing food.

2. List one way we can take care of our teeth.
   - Brush your teeth after every meal.
   - Brush your teeth with fluoride toothpaste.
   - Floss your teeth once a day.
   - Eat less sugary foods.
   - Visit dentist regularly.

3. List one way we can take care of our skin.
   - Avoid using strong soaps. (Shave carefully)
   - Dry your skin with a dry towel.
   - Protect skin from sunlight.
   - Eat healthy food.

4. Why are teeth important?
   - Teeth helps us to chew and digest food.
   - Teeth helps us to talk and pronounce sound clearly.

5. Name the second layer of the skin.
   Dermis

1076 NADI SANGAM SCHOOL

YEAR 5

WHSP #14 - SOLUTION

अभ्यास (Activity)

नीचे लिखे हुए प्रश्नों के जवाब लिखो ।

१. यात्री यात्रा के लिए जा रहे थे ।

२. डाकुओं ने उस अवसर को अच्छा समझा क्योंकि यात्री अपने मगन में धीरे धीरे जा रहे थे । कोई गए रहा था , कोई हंस रहा था और कोई कोई बातों में मस्त चले जा रहे थे ।

३. डाकुओं ने लड़के से पूछा कि तेरे पास क्या है ।

४. लकड़ी ने उन्हें उत्तर दिया कि मेरे पास चालीस रूपये है ।

५. उन्हें बालक की बात पर विशवास नहीं हुआ क्योंकि वह नन्हा सा बालक था ।

६. बालक के पास रुपये कोट के अंदर सिले हुवे थे ।

७. यदि बालक डाकुओं को नहीं बताता तो उन्हें कुछ नहीं पता लगता ।

८. बालक ने सच बता दिया क्योंकि उसकी माँ ने उसे शिक्षा दी थी कि सदा सच बोलना और परमेशवर को न भूलना ।

९. बालक का सच बोलना ठीक था ।

१०. बालक की सच्चाई का डाकुओं के सरदार पर ऐसा प्रभाव पड़ा कि उस ने उसी दिन से लूटमार का काम छोड़ दिया और यात्रिओं का सब धन उन्हें लौटा दिया ।