1075 LOVU SANGAM SCHOOL
ASSESSMENT 2
LITERACY YEAR: 2

NAME: _____ MARKS……../ 20

Section A: Read the comprehension passage and answer the questions

Emma has a new bicycle. It is bright pink and shiny. It was a gift from her uncle. He hid it behind a bush to surprise her.

When Emma looked behind the bush and saw the bicycle. She jumped for joy. It was just what she wanted. She gave her uncle big hug. She loves her new bicycle, and she loves her uncle.

Question

1. What colour is the bicycle?

_____

2. Who was it gift from?

_____

3. Where was it hidden?

_____

4. What did Emma do when she saw the bicycle?

_____

(6 marks)

Section B: Put a question mark (?) at the right place in each of the given sentences.

1. What is your favourite food?

_____

2. Who cooks your food?

_____ (2 marks)

Fill in the blanks .The words are given below.

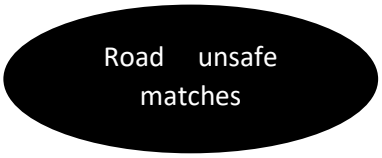

1. Swimming alone is ----------.
2. Playing with ---------- is unsafe.
3. I use the zebra crossing to cross the ----------.

(3 marks)

Section C: Colour the **rhyming words**.

1.	our	out	sour
2.	all	out	about

(2 marks)

Match sounds to the words. (3 marks)

1. ai * should
2. th * painful
3. sh * tooth

Write the plurals (3 marks)

1. one tooth - two _____
2. one dentist - three _____
3. one apple - five _____

Contraction

Write the long form for this contraction (1 mark)

1. I'm _____

1075 Lovu Sagam School
Revision
Literacy

Year: 2
NAME: _____

SECTION A: Reading and Understanding
Read the story and answer the questions
Title: My Pet
Written by/author: Sisilia Duvaga
Illustrated by: Norani Vunakece

MY pet is a cat.

His name is Brad.

He loves chasing rats,

Under the big bat.

He loves rolling on the mat

And sleeps in my hat.

1. Sisilia Duvaga is the _____ of the story.
A. Author B. captain c. Illustrator

2. Norani Vunakece is the _____ of the story.

A. Author B. illustrator c. driver

3. My Pet is the _____ of the story.

A. Setting B. cover c. title

4. Brad loves chasing _____.

A. birds B. cats c. rats

5. Where does Brad sleeps?

A. Hat B. net c. box

6. My pet is a _____.

A. cat B. dog c. horse

7.Brad loves rolling on the _____.

A. mat B. mat c. floor

8. What is the name of the pet?

A. kitty B. brad c. suzi

Section B Vowels

Part A

Write the correct vowel in the correct space

a	e	i	O	u

1. C __ r 2. __ ce -cream_ 3. ___range 4. __nder

Part B: Letter Sound Relationship

Fill in the blanks with the correct sounds

br	oo	fl	pl

1. ___ ___ower 3. __ __ ate

2. B__ __k 4. __ __ o o m

Part C

Phonics

Circle the word **beginning** with the given sound

1.

‘ sh’	Soap	Ship	sand

2. Circle the word **ending** with the given sound

‘t’	Pet	Pig	pray

Section c Punctuation

Rewrite these sentences correctly by writing the capital letters and full stop.

Part A

1.suliasi went to the shop with vilive

_____

2.akanisi is writing her notes

_____

Part B: Contractions

Write the long form for this word

1. He’s- _____

2. She’ll -_____

Part c Nouns and Verbs

Circle the nouns and underline the verbs

A. Mere is sweeping the floor.

B. Ram and Sita is dancing.

Section D: Rhyming words

Write down one word that rhymes with the word:

Part A

1. hat- _____ 2. Fun- _____ 3. Big-_____

Part B-Prepositions

Use in, on

1. Put the rubbish _____ the bin.
2. Mere is sitting _____ the floor

Part c

Past tense

a. walk- _____ b. sit -_____

1075 – LOVU SANGAM SCHOOL

YEAR 2

LIVING AND LEARNING TOGETHER

REVISION

STRAND/SUB STRAND: RELATIONSHIPS AND EMOTIONS

Write Yes or No as your answer

1. We should hurt other people's feelings. _____
2. Say sorry If you do something wrong. _____
3. Congratulate the winning team in a game. _____
4. Talk back to your parents. _____
5. Love your brothers and sisters. _____

Label these emojis below using the correct emotions

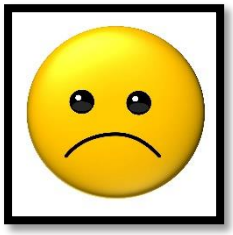
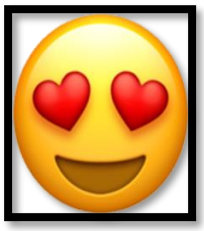
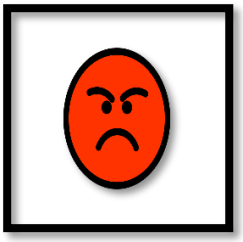
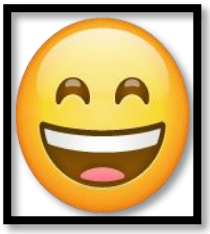
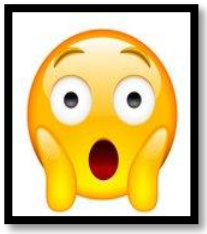

_____ _____ _____ _____ _____

fear	happy	sad	love	angry

Draw and colour your family and friends

1075 – LOVU SANGAM SCHOOL

YEAR 2

LIVING AND LEARNING TOGETHER

ASSESSMENT 2

Matching (10 marks)

1. teacher	A. it is a magic word
2. mother	B. do things together
3. school	C. teach you important things to know
4. "Thank You"	D. cooks food for the family
5. friend	E. a place to learn

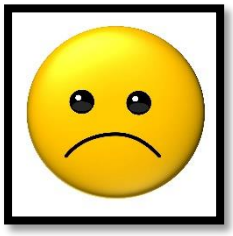

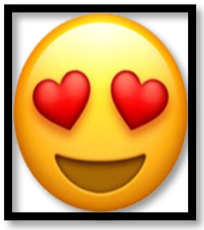

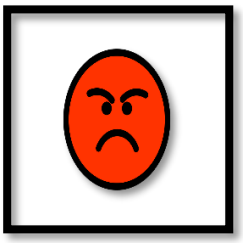

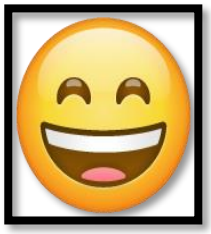

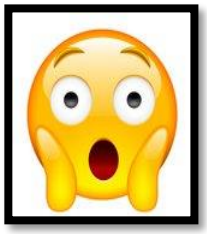

Label these emojis below using the correct emotions (5 marks)

_____ _____ _____ _____ _____

fear happy sad love angry

Draw and colour your family and friends (5 marks)

1075 LOVU SANGAM SCHOOL
ASSESSMENT 2
LEARNING TO KNOW- NUMERACY YEAR: 2

NAME: _____ MARKS……../ 20

Section: A

Write the time shown on each clock (3 marks)

1. a

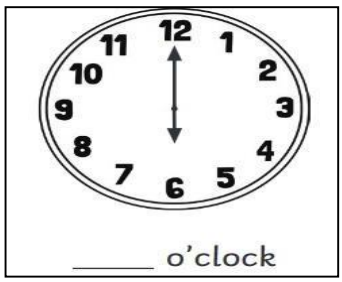

b.

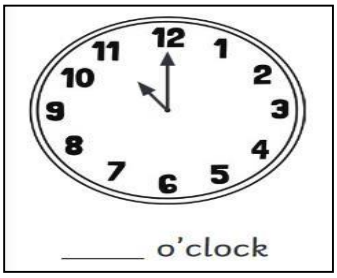

Section: B Tens And Ones -Subtraction (2 Marks)

2. a.

	Tens	Ones
	2	0
–		2

b.

	Tens	Ones
	3	0
–		5

Section: C

3.

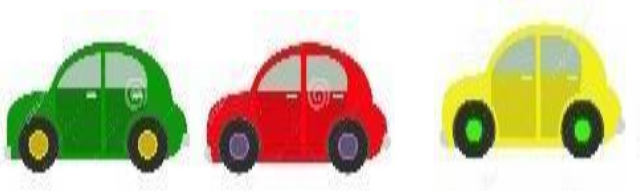

Repeated Addition and Multiplication. There are 3 cars. How many tires altogether? (3 marks)

Multiplication

------ Cars X ------- tyres = 12

Repeated Addition

------ + ------ + ------ = ☐

4.

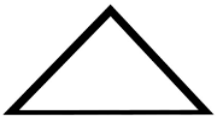

Shapes and Properties (2 marks)

Name the shapes _____

How many sides? _____

Section D

Word Problems (2 marks)

5. Timoci has $1.00 with him. He went to the shop to buy an ice-cream cost 50 cents and a pencil cost 20 cents.

a. What is the **total amount** he had spent in the shop?

_____

b. What would be **change** after spending the two items?

Measurement-Grams and Kilograms (4 marks)

6. 5kg = _____g

7. 4 kg = _____g

8. 2000 grams = _____kg

9. 3000 grams = _____ kg

10.

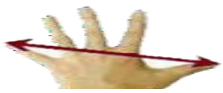

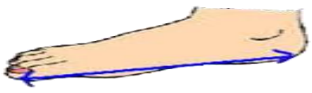

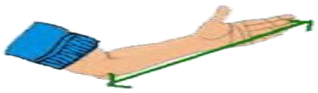

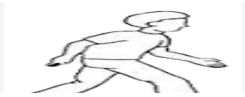

Non-Standard Units in Length (4 marks)

Non-standard unit of length was used in the olden days. They are **hand span**, **foot, cubit and pace.**

Name these non-standard units of length

_____ _____ _____ _____

1075 Lovu Sangam School

Numeracy

Revision

Year: 2

SECTION A: MUTIPLE CHOICE

NAME: _____

CIRCLE THE CORRECT ANSWER

1. A _____ is an information shown in a table or on the graph.

   A. Picture B. data c. list

2. A data can be represented or analysed using a _____.

   A. Graph B. diagram c. chart

3. A word that describes the chances of an event can happen is _____.

   A. unlikely B. likely c. not likely

4.

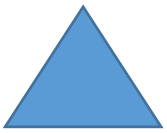

Study the shape below:

The name of the shape above is

A. Pentagon B. hexagon c. triangle

5.

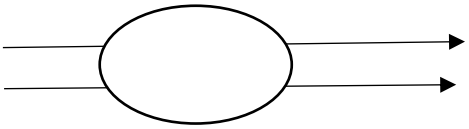

What is the correct direction shown above?

A. Left B. right c. through

6. In ascending order, the correct order of number is:

A. 95 85 75 65

B. 75 65 95 85

c. 65 75 85 95

7. 96 is written as

A. sixty nine

B. ninety six

c. nine six

8.

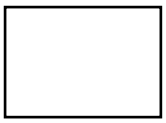

How many corners does a square has?

A. 3 B. 2 C. 4

Section B

PART 1 True OR False

a. A circle has no sides. _____

b .Hexagon has 7 sides _____

c. A short hand in the clock is called hour hand _____

d. A long hand in the clock is called minute hand _____

e. A longer side of a shape is called width _____.

f. A shorter side of a shape is called length _____.

Section c:

Properties of shapes

a. 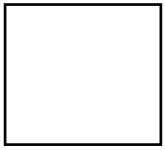

i) How many corners? _____

ii) How many sides? _____

iii) The length of all the sides are of the . (same/different) in the length

b. 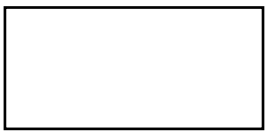

i) How many corners? _____

ii) How many sides? _____

iii) The length of all the sides are of the . (same/different) in the length

Count the Money

c. 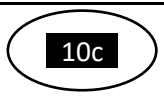

+ 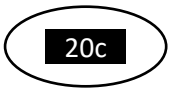

= _____

d. 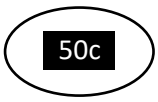

+ 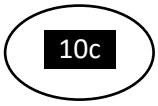

= _____

e. Write down months of the year starts with the letter

'S' -_____ 'J' -_____

f. Write down seven days of the week.

_____

_____

_____

_____

_____

_____

_____

1075 – LOVU SANGAM SCHOOL

YEAR 2

LEARNING TO KNOW – SCIENCE

WORKSHEET 14

STRAND	Earth and Beyond
SUB STRAND	Our changing Earth
CONTENT LEARNING OUTCOME	What is climate change and how can we help prevent it?

1. When the weather pattern changes all of a sudden it is known as **climate change**.
2. This includes having a very hot temperature and very little rain.
3. Some of the things we do are causing climate change.

Examples:

Burning rubbish, cutting down trees, dumping oil and waste in the oceans and rivers.

Below are some ways of preventing climate change

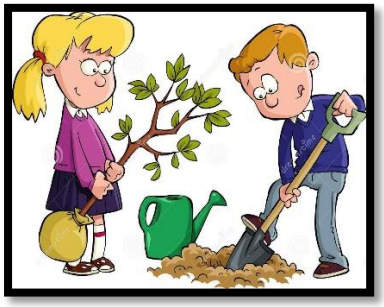

Plant more trees and cut less.

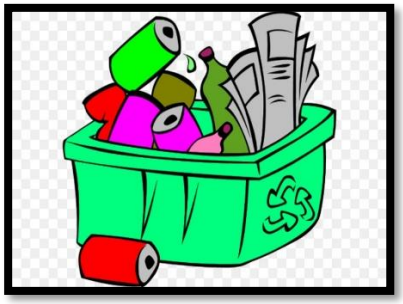

Reuse and recycle cans, bottles and papers.

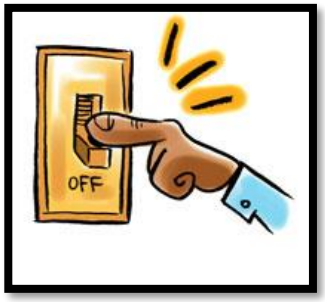

turn off electricity when not in use.

Activity: This area has less trees. Draw and colour new trees in this area to help prevent climate change.

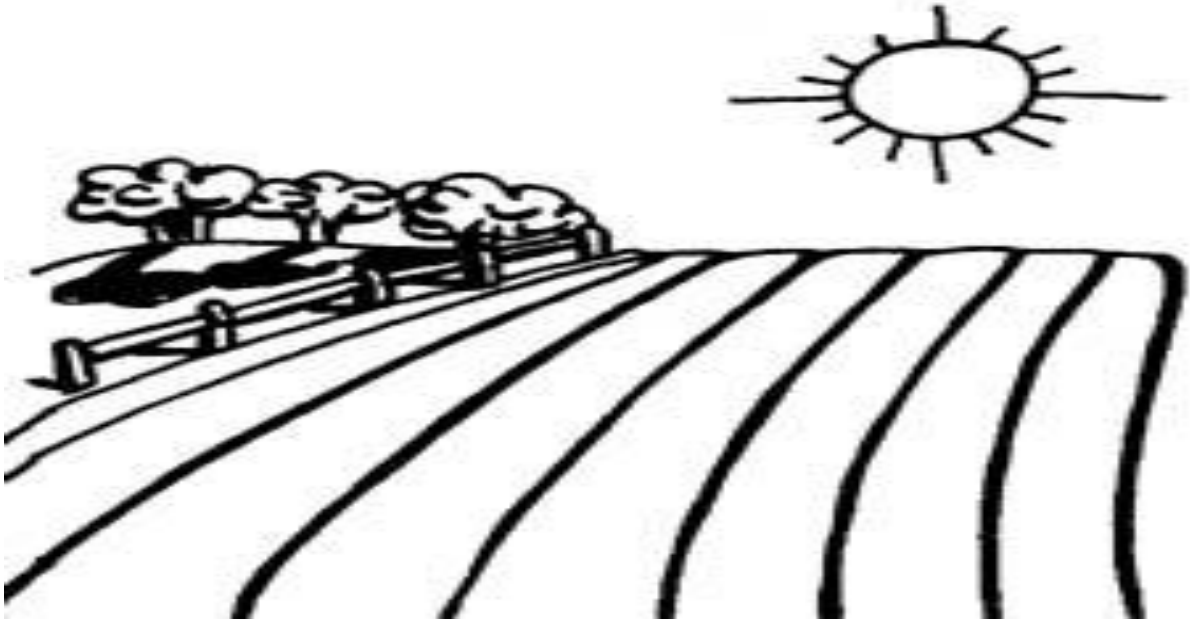

1075 – LOVU SANGAM SCHOOL

YEAR 2

LEARNING TO KNOW – SCIENCE

ASSESSMENT 2

Multiple Choice (10 marks)

1. Plants give us _____ to breath.

A. air B. water

2. A turtle has _____ to protect its skin.

A. Feathers B. shells

3. Plants that have flowers are called:

A. flowering plants B. beautiful plants

4. Birds need _____ to help them fly.

A. legs B. wings

5. Our environment is also known as our _____

A. Surrounding B. tree

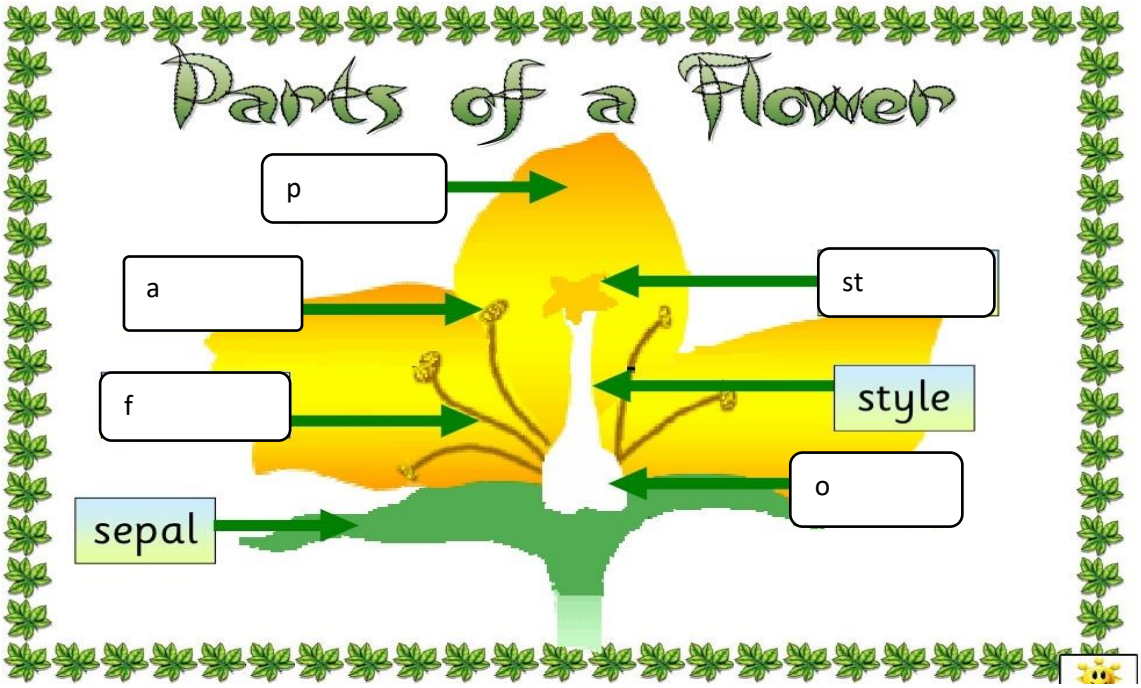

Label parts of a flower (10 marks)

1075 LOVU SANGAM SCHOOL
ASSESSMENT 2
VERNACULAR

YEAR: 2

NAME: _____ MARKS……../ 20

पढो और दिए गए अभ्याश को पूरा करो। (6 marks)

रमन इधर-उधर मत भटक । बटन मत पटक । उधर रख ।

रबड़ रख । कलम पकड़ । अब सड़क पर मत ठहर ।

बस पकड़ कर शहर चल ।

I. दिए गए अनुच्छेद को पढ़कर सही उत्तर के सामने ✓ का और गलत के सामने X का निशान लगाओ-(✓OR X)

1.रमन इधर-उधर भटक । ☐

2.रमन सड़क पर ठहर । ☐

II. नीचे दिए गए वाक्यों में सही उत्तर के नीचे रेखा खींचो-

UNDERLINE THE CORRECT ANSWER.

1.(बटन / बरतन) मत पटक ।

2. बस पकड़ कर (शहर / नहर) चल ।

(6 marks)

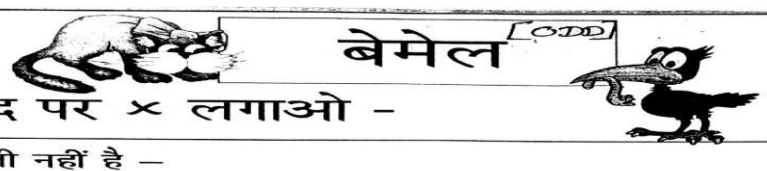

उस शब्द पर × लगाओ –

१. जो सब्ज़ी नहीं है –

अदरक अजगर कटहल परवल

२. जो बरतन नहीं है –

कलम जग कलश थरमस

३. जिसको पी नहीं सकते –

जल रस शरबत शहर

४. जिसमें रह नहीं सकते –

घर भवन बतख महल

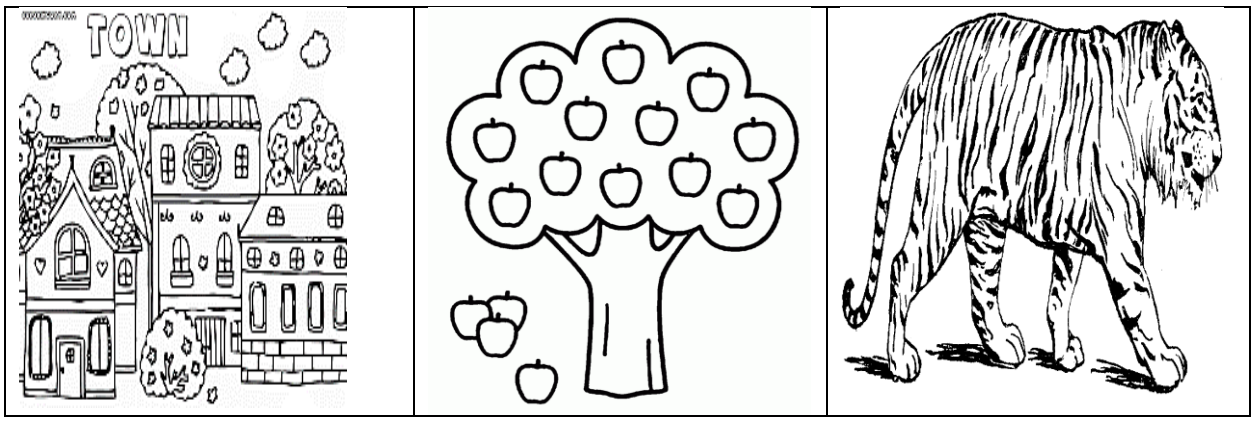

वर्ग के अनुसार चित्रों मे रंग भरव्यक्ति - व्यक्ति - (3marks)

(5 marks)

2. नीचे दिए शब्दों को चुनकर सही सूची ः नाएँ-

बैल	सहेली	चिड़ा	महारानी	भाभी
चुहिया	कुत्ता	पोती	सिंह	धोबी

स्त्रीलिंग	पुल्लिंग
_____	_____
_____	_____
_____	_____
_____	_____
_____	_____

1075 Lovu Sangam School

Vernacular

Revision Year: 2

Name: _____

संज्ञा

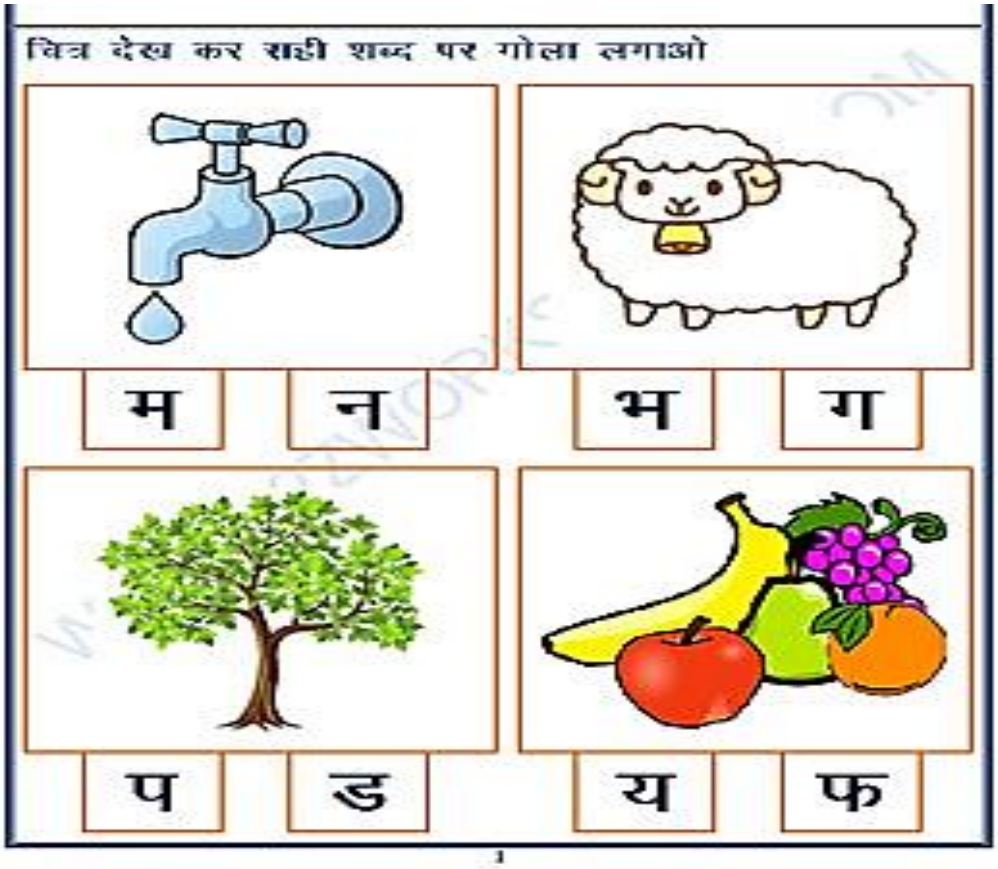

नीचे लिखे वाक्गयों में से संज्ञा शब्द रेखाकित करे ।

1. मैं गेंद खेल रहा हूँ ।
2. टेबल पर किताब रखी है ।
3. माँ घर पर है ।
4. लड़का रो रहा है ।
5. पेड़ पर मत चड़ ।

सही विलोम शब्द चुनिए :

रात	गंदा	नीचे	उधर	ठंडा
पतला	छोटा	रोना	बुरा	बाहर

अंदर - _____

ऊपर - _____

गरम - _____

दिन - _____

मोटा - _____

इधर - _____

साफ़ - _____

अच्छा - _____

बड़ा - _____

हँसना - _____

1075 – LOVU SANGAM SCHOOL

YEAR 2

PHYSICAL DEVELOPMENT, HEALTH AND WELL BEING

REVISION

STRAND/SUB STRAND: GROWTH AND CHANGES

FILL IN THE BLANKS

1. Growing means an increase in _____ and _____.
2. _____ food helps us to grow _____ and stronger.
3. Babies need _____ to grow.

bigger	weight	fresh	height	milk

MATCHING

1. Girls	A. how tall you are
2. Boys	B. how heavy you are
3. Weight	C. hips grow wider
4. Height	D. muscles get bigger and stronger

DRAWING AND COLOURING

Draw some food that helps us to grow

1075 – LOVU SANGAM SCHOOL

YEAR 2

PHYSICAL DEVELOPMENT, HEALTH AND WELL BEING

WORKSHEET 15 – ASSESSMENT 2

Multiple Choice: Circle the correct answer (10 marks)

1. We must learn to speak _____
A. rudely B. politely

2. It is good to keep good _____
A. disease B. friends

3. When playing, we must respect the _____
A. Referee B. ball

4. Always obey the game _____
A. Rules B. uniform

5. Raise your _____ if you want to speak
A. head B. hand

True or False (5 marks)

1. Be a bad looser after the game. _____
2. Say please if you do something bad to someone. _____
3. Stay away from bad people. _____
4. Listening to your parents. _____
5. Be greedy to others. _____

Draw and colour 5 some sports equipment that we use in school. (5 marks)

1075 – LOVU SANGAM SCHOOL

YEAR 2

I-TAUKEI 14

REVISION

STRAND/SUB STRAND: Listening and Communicating

E dua tiko na noqu koli.

E yacana ko Rini.

E yalewa ko koya.

E dau taleitaka na gunu sucu.

Wilika ka Sauma na taro era

1. Na manumanu cava e tukuni tiko eke?

   _____

2. Ko cei na yaca ni koli?

   _____

3. E koli tagane se koli yalewa?

   _____

4. Na cava e dau taleitaka na koli?

   _____

5. E manumanu Vinaka se ca na koli?

   _____

1075 – LOVU SANGAM SCHOOL

YEAR 2

I-TAUKEI 15

ASSESSMENT 2

Wilivola kei na Saumi Taro (10 na maka)

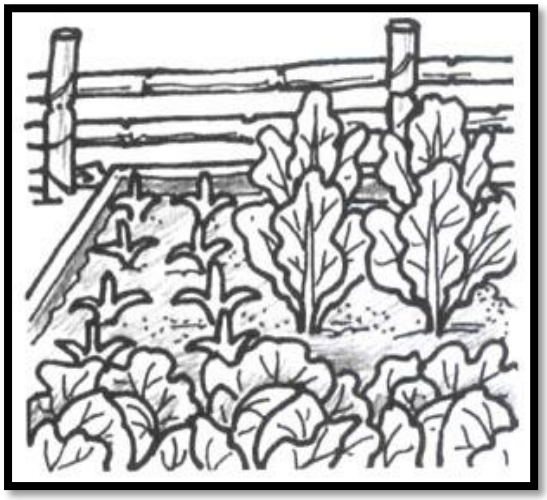

Oqo e dua nai teitei.

E tiko ena yasa ni neitou vale.

Era tei tu kina na kakana bulabula.

Na kaveti, letisi kei na tomata

1. Oqo e dua na i _____.
2. E tiko ena yasa ni neitou _____.
3. Era _____ tu kina na _____ bulabula.
4. Na _____, letisi kei na tomata.

Vosa Veibasai (10 na maka)

1. Bulabula - _____
2. Vinaka - _____
3. Kaukauwa - _____
4. Mamaca - _____
5. Butobuto - _____

rarama

malumalumu

matemate

ca

suasua