1076 NADI SANGAM SCHOOL

WEEKLY HOME STUDY PACKAGE 21
FORMATIVE ASSESSMENT 3

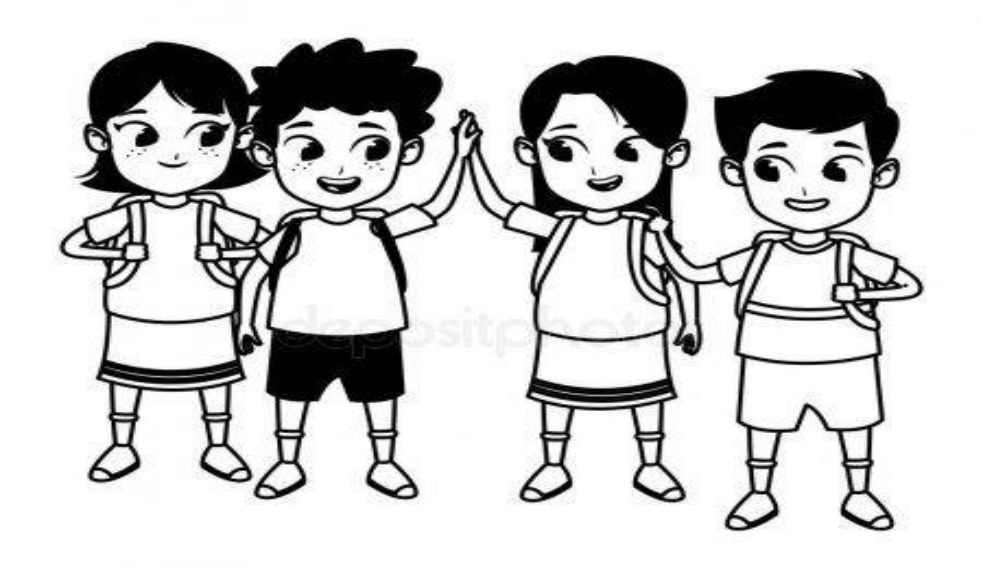

29.11.21 – 03.12.21

YEAR 6

1076 NADI SANGAM SCHOOL

YEAR 6

HOME STUDY PACKAGE 21

FORMATIVE ASSESSMENT 3

MATHS

MARK 20 **NAMES: _____**

SECTION A **(12m)**

To interpret pie graph

A pie graph is always shown as a number of sectors within a circle.

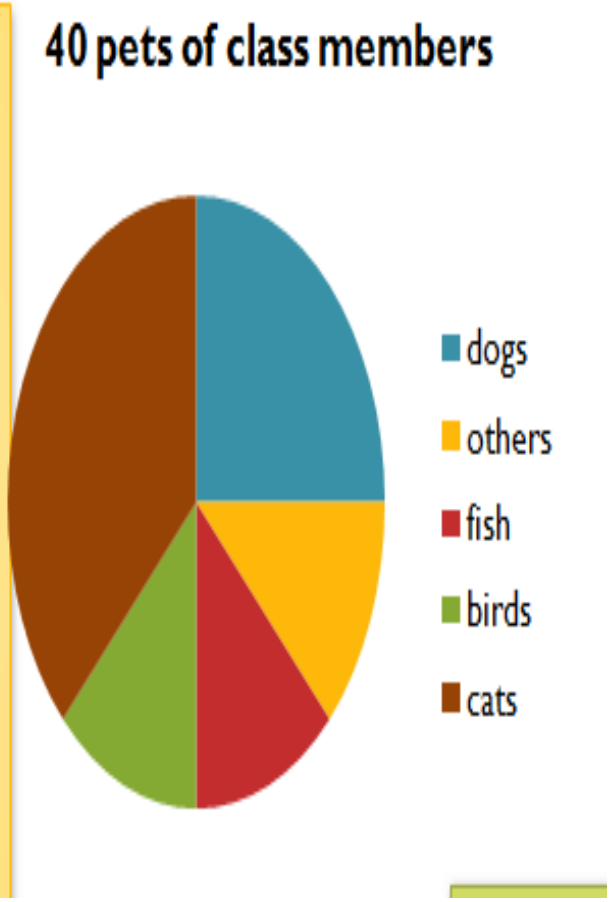

Interpret this pie graph to answer the following questions:

a. Which pet is the most common ?

_____

b. Approximately how many dogs are represented by the dogs' sector ?

_____

c. Approximately how many birds are represented by the birds' sector ?

_____

d. If the total of the 'fish', 'birds', and 'others' equals the number of 'cats' represented, how many 'cats' are kept as pets by members of this class ?

e. What angle is represented by dogs' sector? _____

f. What fraction of the class has fish and others as their pets? _____

SECTION B **(8m)**

To construct and interpret picture graphs.

Refer to the key to interpret this picture graph and use it to answer the questions.

school	Year 6 students
Ro Camaisala	
SSM	
Assemblies of God	
St. Thomas Aquinas	
Deenbandhoo	
	= 40 children

a. How many year 6 children are at Ro Camaisala school ?

_____

b. Of the schools surveyed , which one has the most student in year 6 ?

_____

c. How many year 6 classes would there probably be at Assemblies of God ?

_____

d. Are the numbers of year 6 children at SSM the same as that of Assemblies of God ?_____

e. The number of year 6 children at Deenbandhoo is .....

f. How many children altogether were counted in the survey ?

_____

Use the data above to draw a bar graph below.

1076 NADI SANGAM SCHOOL

YEAR 6

HOME STUDY PACKAGE 21

FORMATIVE ASSESSMENT 3

ENGLISH

TOTAL: 20 MARKS **NAME: _____**

SECTION A: COMPHREHENSION (10marks)
Circle the letter of the best answer to each question.

Passage 1

Tuesday is mail day for us. We don't have a road into our place in the Marlborough sounds, so our mail comes to us by boat. Our mail boat, the 'Glenmore', runs from the nearest part of Havelock. Each day it goes to different places. On Tuesday it is our turn. On Tuesday morning we put the letters we have written and the parcels we want to send, inside a green canvas bag. Sunday and Monday evenings is usually spent writing letters all ready for posting on Tuesday.

At about ten o'clock, we walk down to the jetty with our neighbors to wait for the "Glenmore" to arrive. It is a good time to chat and exchange the goat, all come down to the jetty. We are the first on the mail run for Pylorus sound. There is always a feeling of excitement as we see the boat coming around Black's Point because as well as the mail; the 'Glenmore' brings newspapers and groceries if we order them. When the 'Glenmore' pulls alongside, we quickly swap our bag of outgoing mail for our bag of incoming mail and whatever else captain Warwick Young has brought for us. If the tide is low, we have to lean right over the edge of the jetty to reach the boat below, so we like high tide the best.

Then the boat is on the same level as the jetty and swapping mail bags or collecting a box of groceries is easy. The boat doesn't stop for long as it has a long way to go after leaving our place. It won't be back until half past five in the afternoon. After we wave goodbye to the 'Glenmore' and its passengers, we wander off up to the house and make a cup of tea before opening our mail bag. Mail day is like a Sunday for us. We spend most of the morning reading letters from our families and friends and catching up on the week's newspaper. But most of all, we enjoy looking through our library books which we order from the 'Books by mail 'service in Christchurch. Mail day is our favorite day of the week.

Questions

1. Why is the mail delivered by boat?
   A. It is nearer by sea
   B. They live on an island
   C. No roads go to their place
   D. They wish to receive their mail by boat
2. When does the mail boat come to the Marlborough sounds?
   A. Monday
   B. Tuesday
   C. Wednesday
   D. Thursday

3. The name of the mail boat is the
   A. 'Warwick' B. 'Glenmore'
   C. 'Malborough' D. 'Pelrrous sound'
4. What do they do on Sunday and Monday evenings?
   A. write letters B. play with their pets
   C. exchange news and chat D. sit by the fire and tell stories
5. What time does the mail boat arrive? It arrives
   A. at five o'clock B. after ten o'clock
   C. a quarter to ten D. at a half past nine

SECTION B: Usage

Read the whole story before beginning to write. (5m)

The tiger is the largest in the cat family. It has yellowish skin _____ black stripes on its head, body and tail. Because of its _____ man and other animals find it _____ to see it in the jungle. The tiger usually _____ in the day and hunts at night. Tigers are found _____ tropical countries.

SECTION C: Opposites (5m)

1. Clever-_____
2. Hardworking-_____
3. Bright-_____
4. Enemy-_____
5. Smooth-_____

1076 NADI SANGAM SCHOOL

YEAR 6

HOME STUDY PACKAGE 21

FORMATIVE ASSESSMENT 3

HINDI

संस्कृति

पहला भाग

सही जवाब लिखिए | (अंक : 7)

१. जीवन संदेश के दो लक्षण बतलाइये?

२. मित्रता कैसे होनी चाहिए?

३. हमारा वाणी कैसा होना चाहिए?

४. एक सामान व्यवहार का क्या अर्थ हैं?

५. इस बात पर चर्चा करो! सत्य के जीत हमेशा होती हैं।

<u>कोष्ठक में से सही शब्दों को चुनकर इन वाक्यों को पूरा करो</u> । (5marks)

१. उस _____ टोपी गिर गई । (की , का)

२. बच्ची भूख से _____ है । (रोता , रोती)

३. रमेश तो अभी विवाह नहीं _____। (करेगी , करेगा)

४. गाय दूध _____ है । (देता , देती)

५. वे बच्चे अधिक शोर _____ हैं । (मचाता , मचाते)

<u>इन शब्दों को सुधार कर लिखो</u> I (5marks)

१. फिजी - _____

२. पीताजि - _____

३. पुसतक - _____

४. अधयापक - _____

५. पठशाला - _____

<u>चित्र</u>

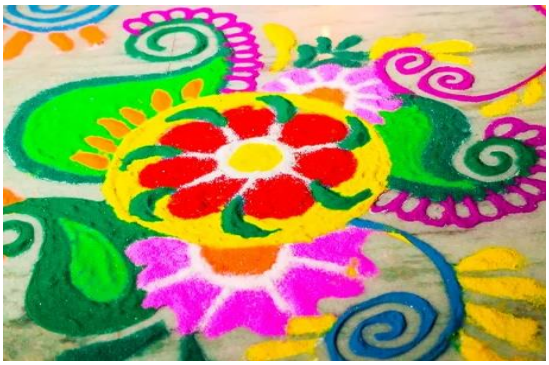

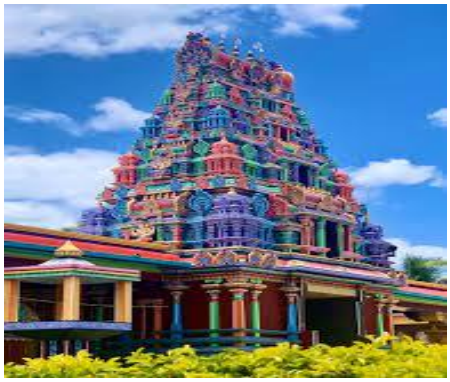

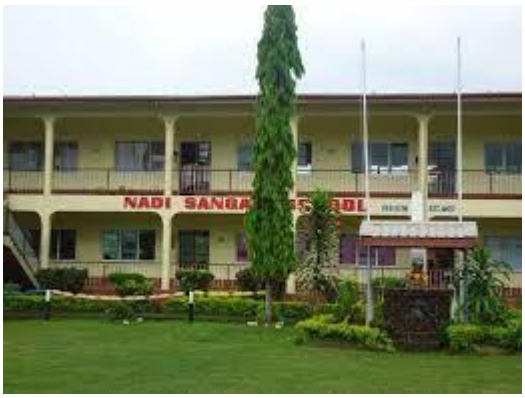

चित्र देख कर इनके नाम लिखिए (3marks)

पाठशाला	मंदिर	रंगोली

1076 Nadi Sangam School

Year 6- Vosa VakaViti

HSP 21 (Formative Assessment)

29/11/21 – 03/12/21

A. Vakasavuitukutuku: Vakasavuya vakadodonu na veitukutuku e ra.

1. "Sa yaco mai na vulagi," a sauma ko Nasi.
2. "A cava na gone?" a taro ko turaga ni mataqali.

B. Vola vakadodonu na yatuvosa: Vakadidigo.

1. e rau na gole ki batiki o seru kei emosi ena siga vukelulu
2. mo dau savata vakavinaka na ligamu a vakananumi karolina ko tinana

C. Wiliwili: Vola vakadodonu na wiliwili e gadrevi.

1. Au na la'ki tereni e na yakavi nikua. (lewe rua)
2. E a sotavi koya mai Levuka ena macawa sa oti. (lewe levu)

D. Vosa Sucu: Vakayagataka na vosa sucu dodonu ni vosa e viribaiti koto.

1. E ra sa baci **(kaci)** me ra sa lako.
2. Au **(rai)** voli ga eke ka'u mani kunea kina.

E. Vakarau Vakavanua/ Itovo Vakavanua:

1. Vola mai e so na iyau vakaViti ka dau kau e na gauna ni tevutevu?

   Vola mai e so na iyau vakaViti ka dau kau e na gauna ni somate?

1076 NADI SANGAM SCHOOL

YEAR 6

HOMESTUDY PACKAGE 21

FORMATIVE ASSESSMENT 3

ELEMENTARY SCIENCE

MARKS:20 **NAME: _____**

SECTION A **MULTIPLE CHOICE** **5 Marks**

1. The science equipment that measures temperature is called the _____.
A. flask. C. thermometer.
B. beaker. D. measuring cylinder

2. The process that changes solid directly to gas is known as _____.
A. melting. C. sublimation.
B. evaporation. D. condensation.

3. The disadvantage of using crude oil as a source of energy is that _____.
A. it is a very versatile fuel.
B. oil drilling endangers the environment and ecosystem.
C. it is used to produce things like plastics and heating oil.
D. it can be refined and used to create many different useful products.

4. Soil erosion is caused by _____.
A. rain, wind and heat. C. heat, day and wind.
B. day, snow and rain. D. night, wind and temperature.

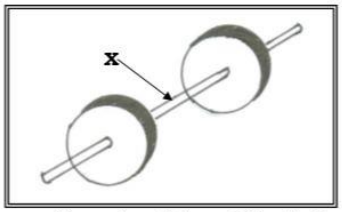

Study the picture below and answer question 5

Source : *Elementary Science 5*, Pupils Book.

5. The part labeled ***x*** ix the _____

A. Wheel C. Pulley

B. Axel D. Gears

SECTION B TRUE OR FALSE 5 Marks

Read the following statements carefully. **Write (T) for True or (F) for False** against the number of each statement.

1. Sand is not produced by the weathering of rocks._____
2. Products are substances formed in a chemical reaction._____
3. The simplest way of **Artificial Reproduction** in plants is by using cuttings._____
4. Spring tide is also known as King tide._____
5. Electromagnet picks up pins._____

SECTION C MATCHING 5 Marks

Match the items in **Column I** with the items in **Column II**.

Column 1		**Column 11**
1. Gears		A. Earth's only natural satellite
2. Tides		B. Wheels with teeth.
3. Moon		C. Water, ice, acids, salt, plants, animals, changes in temperature.
4. Agents of Weathering		D. Is a grooved wheel or a combination of grooved wheels.
5. Pulley		E. Alternate rising and falling of the sea levels.

SECTION D **FILL IN THE BLANKS** **5 Marks**

Fill in the **blanks** using the words in the box given below.

Hydro- electric	**Anther**	**Neap**	**Spring**	**Moon**	**deforestation**

1. The cutting down of trees without replanting is known as _____.
2. _____ tide occurs when the sun, moon and the earth are in a straight line.
3. _____power uses a water turbine and generator.
4. _____ produces pollen grains.
5. _____ causes tides.

All The Best

Stay Safe

1076 NADI SANGAM SCHOOL

YEAR 6

HOME STUDY PACKAGE 21

FORMATIVE ASSESSMENT 3

HEALTHY LIVING

MARKS : 20 **NAME: _____**

SECTION A **MULTIPLE CHOICE** **5 MARKS**

1. One's lifestyle and the environment they live in mostly affects ones _____ .

A. health. B. income.

C. eyesight. D. education.

2. Food that are full of nutrients and can be readily available are _____.
A. junk food.
B. fatty meat from shops.
C. snacks and fizzy drinks
D. vegetables and fruits from the garden.

3. Teenagers low self-esteem _____.
A. solve problems easily.
B. think highly of themselves.
C. can do anything required of them.
D. have a hard time finding solutions to problems.

4. A common epidemic after a natural disaster in Fiji is _____.
A. typhoid. C. diabetes.
B. cancer. D. high blood pressure.

5. A sprain is _____.
A. a cracking or breaking of a bone.
B. blood escaping from the circulatory system.
C. a type of injury to flesh or skin caused by dry heat.
D. when ligaments around a joint are overstretched or torn.

SECTION B TRUE OR FALSE 3 Marks

Read the following statements carefully. **Write (T) for True or (F) for False** against the number of each statement.

1. Be prepared to evacuate in case of emergency._____
2. Understanding situations do not help to calm your anger._____
3. Nerve cells work by a mixture of chemical and physical action._____

SECTION C MATCHING 4 Marks

Match the items in **Column I** with the items in **Column II**. Write the letter of your best choice in the box provided next to the numbers .

COLUMN 1		COLUMN 11
1. Synovial Fluid		A. Reduce friction between joints during movement
2. Ear canal		B. Any of the large veins by which the blood is returned to the right atrium of the heart
3. Vena Cava		C. Cough and influenza
4. Communicable disease		D. Directs sound to the middle ear

SECTION D DIAGRAMS 3 Marks

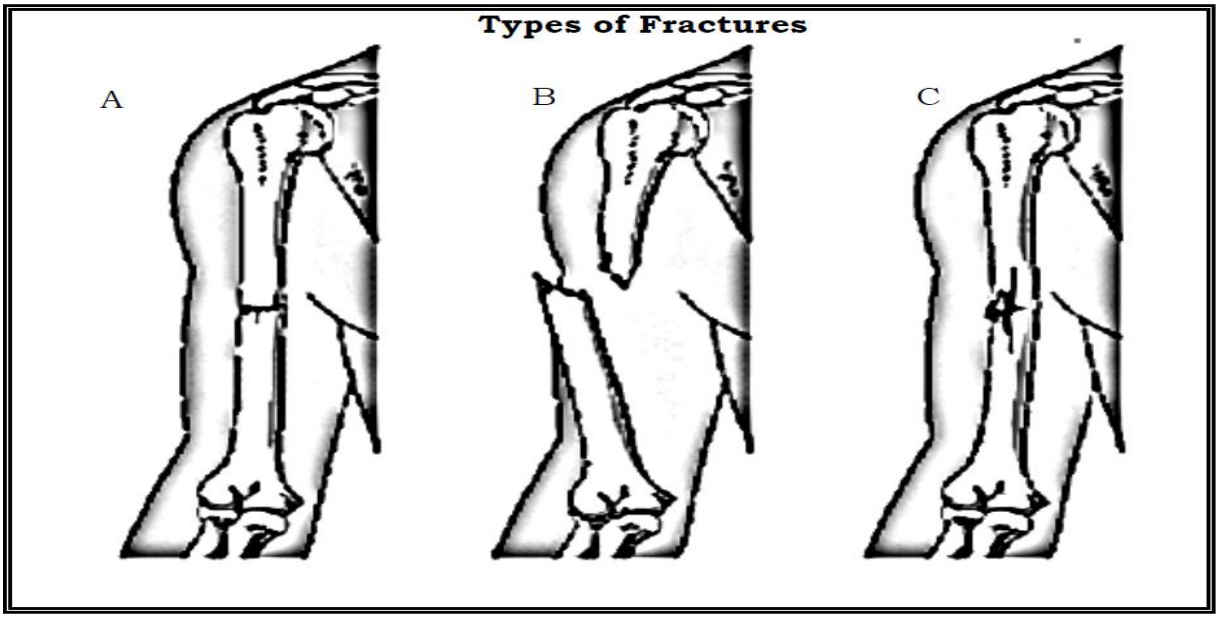

Label the diagrams correctly

Name the types of fracture below.

Compound	Greenstick	Simple	Burn	Sprain

A. _____

B. _____

C. _____

SECTION E LONG ANSWER QUESTIONS 5 Marks

1. Why is environmental conservation important?

   _____

   _____

2. What does an Eustachian tube do?

   _____

   _____

3. Keeping indoors is a necessity during disasters.
   Name a problem if people do not take heed of such warning.

_____

_____

4. Why should we recycle?

_____

_____

5. Why are there diseases during any natural disasters?

_____

_____

All The Best

Stay Safe

1076 NADI SANGAM SCHOOL

YEAR 6

HOME STUDY PACKAGE 19

SOCIAL STUDIES

FORMATIVE ASSIGNMENT 3

SECTION A: Multiple Choice (5marks)
Circle the best answer.

1.What is the Capital of Fiji?
A. Suva B. Ba
C. Labasa D. Nadi

2.Lines running east-west across the map is called _____.
A. meridians of longitude B. equator
C. parallel of latitudes D. latitudes

3.Name the widest river in Fiji.
A. Sigatoka River B. Ba River
C. Rewa River D. Dreketi River

4.How many cities are there in Fiji Islands.
A. 2 B.4
C. 6 D.10

5.Which city is known as sugar city?
A. Nadi B. Lautoka
C. Suva D. Lomaiviti

SECTION B: **True/False (5marks)**

1.Labasa is located in Vanua Levu. _____

2.Rewa River is the longest river in Fiji. _____

3.Lautoka is located in the western division. _____

4.Fiji is located in the South Pacific Region. _____

5.Nadi is the old capital of Fiji. _____

SECTIONC: Short Answers (5marks)

1.Name two features of a map.

_____

_____

2. Define the term drought.

_____

_____

3. What is meridian of longitude?

_____

_____

4.Which place is famous for turtle calling?

_____

_____

5.Name the four divisions in Fiji.

_____

_____

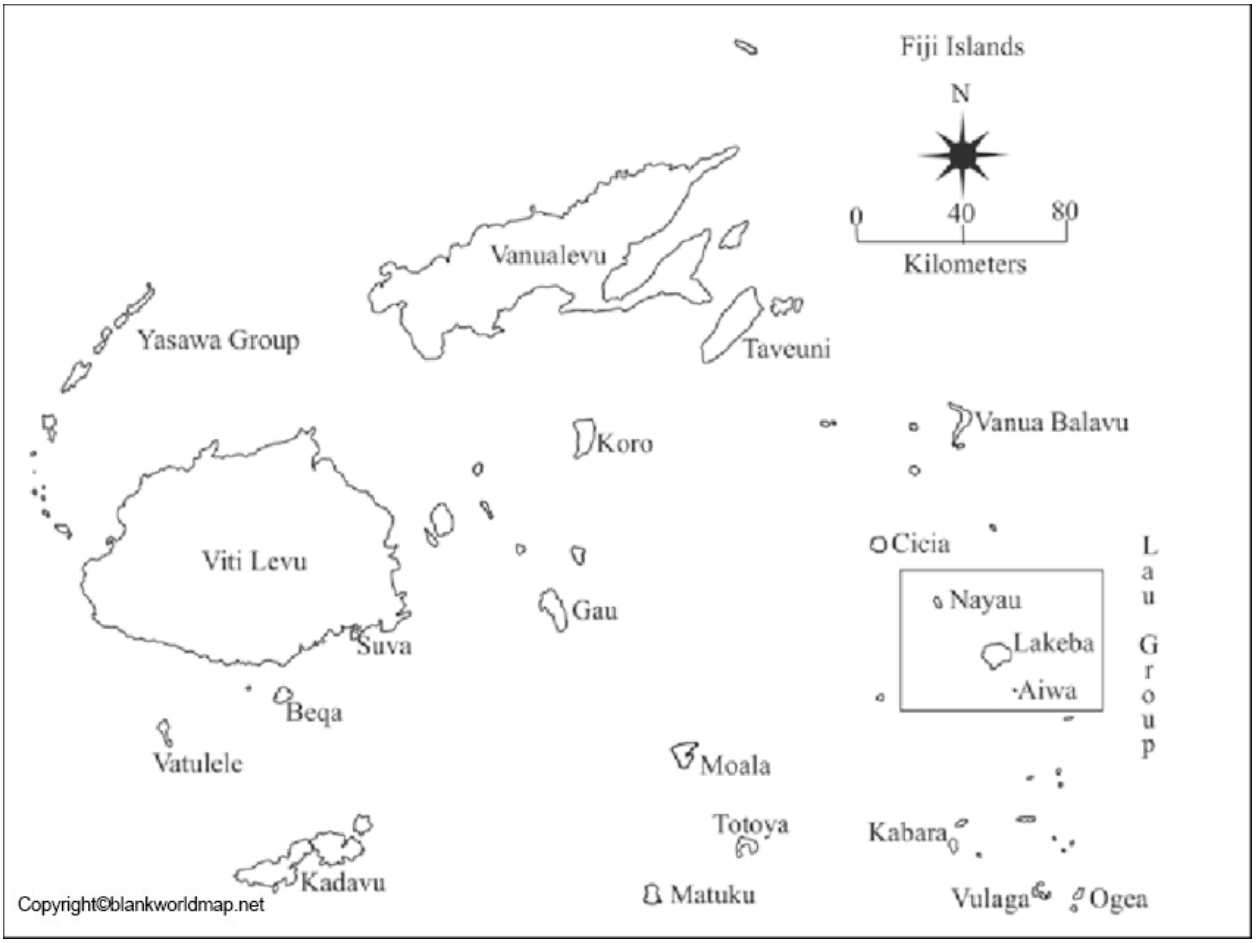

SECTION D: Mapping (5marks)

Given below is a map of Fiji Islands.

Label

1. Nadi Town
2. Lautoka City
3. Labasa Town
4. Levuka Town
5. Savusavu Town

Fiji Islands
N
0
40
80
Kilometers
Vanualevu
Taveuni
Yasawa Group
Koro
Vanua Balavu
Viti Levu
Cicia
Nayau
Lakeba
Aiwa
Lau Group
Gau
Suva
Beqa
Vatulele
Moala
Totoya
Kabara
Kadavu
Matuku
Vulaga
Ogea
Copyright©blankworldmap.net

NADI SANGAM SCHOOL
HOME STUDY PACKAGE #21
COMPUTER STUDIES
YEAR 6

29th November to 3rd December 2012

Revisional Activities

Draw the Storage Devices

Digital Video Disk (DVD)	**Universal Serial Bus (USB)**
Floppy Disk	**External Hard Drive**
Compact Disk (CD)	