SHEET 1

PENANG SANGAM HIGH SCHOOL

P. O. BOX 44, RAKIRAKI

LESSON NOTES - 26

SCHOOL: PENANG SANGAM HIGH **SUBJECT: TECHNICAL DRAWING** **YEAR/ LEVEL: 11 C/D**

Strand	TD11.1. GEOMETRY
Sub - Strand	TD11.1.4 SOLID GEOMETRY & SURFACE DEVELOPMENT
Content Learning Outcome	TD11.1.4.1 Draw the auxiliary views of truncated solids and identify and develop skills in constructing developments of interpenetration of prisms and cylinders.

SOLID GEOMETRY AND SURFACE DEVELOPMENT

- Continued from Worksheet 25

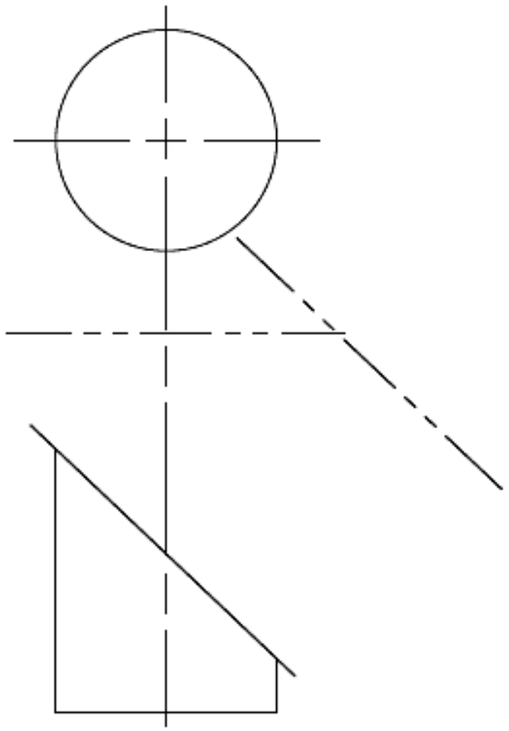

Given: The plan and elevation of a truncated Cylinder.
Required: Draw the true shape and half development of the truncated Cylinder.

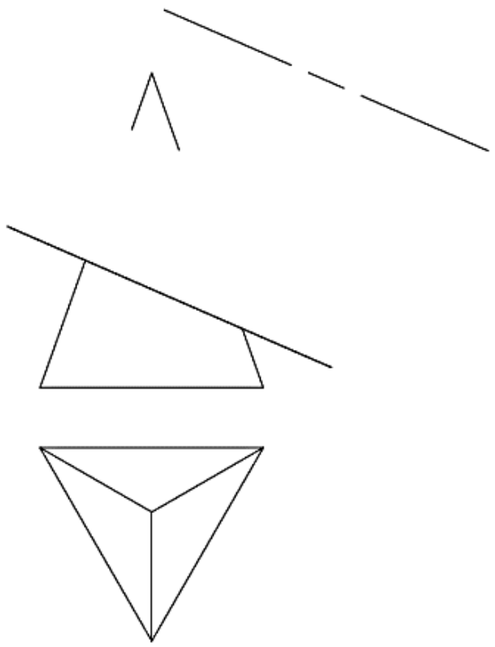

Given: The plan and elevation of a truncated triangular pyramid.
Required: Complete the elevation and the sectional plan.
Draw the development of the frustrum.

SHEET 2

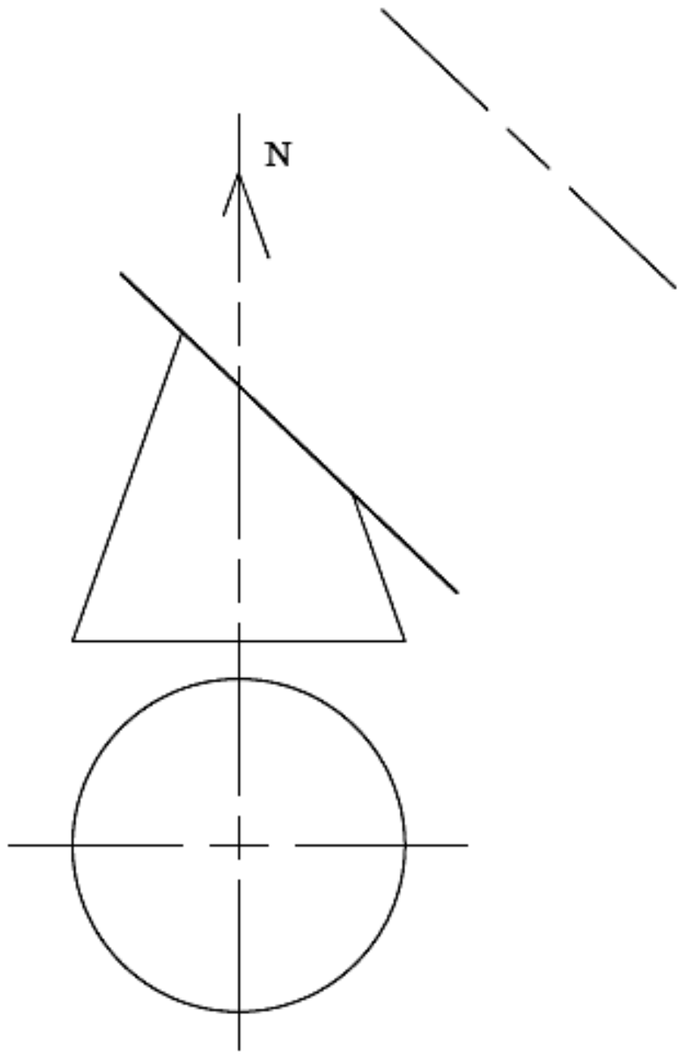

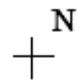

Given: The plan and elevation of a truncated Cone.
Required: Complete the sectional plan and the true shape
Draw the development.

THE END