3055 BA SANGAM COLLEGE

PH: 6674003/9264117 E-mail: basangam@connect.com.fj

WORKSHEET 25

SCHOOL: BA SANGAM COLLEGE **YEAR: 11** **Name:_____**

SUBJECT: GEOGRAPHY

Strand	1. Physical Geography
Sub Strand	1.2 Relief
Content Learning Outcome	GEO 11.1.2.1 Explore the different types of relief, their formation and discuss how landform is affected by climate change and their interrelationship with human activities and ecology.

Revision – Physical Geography (RELIEF)

A. Mapping

a.

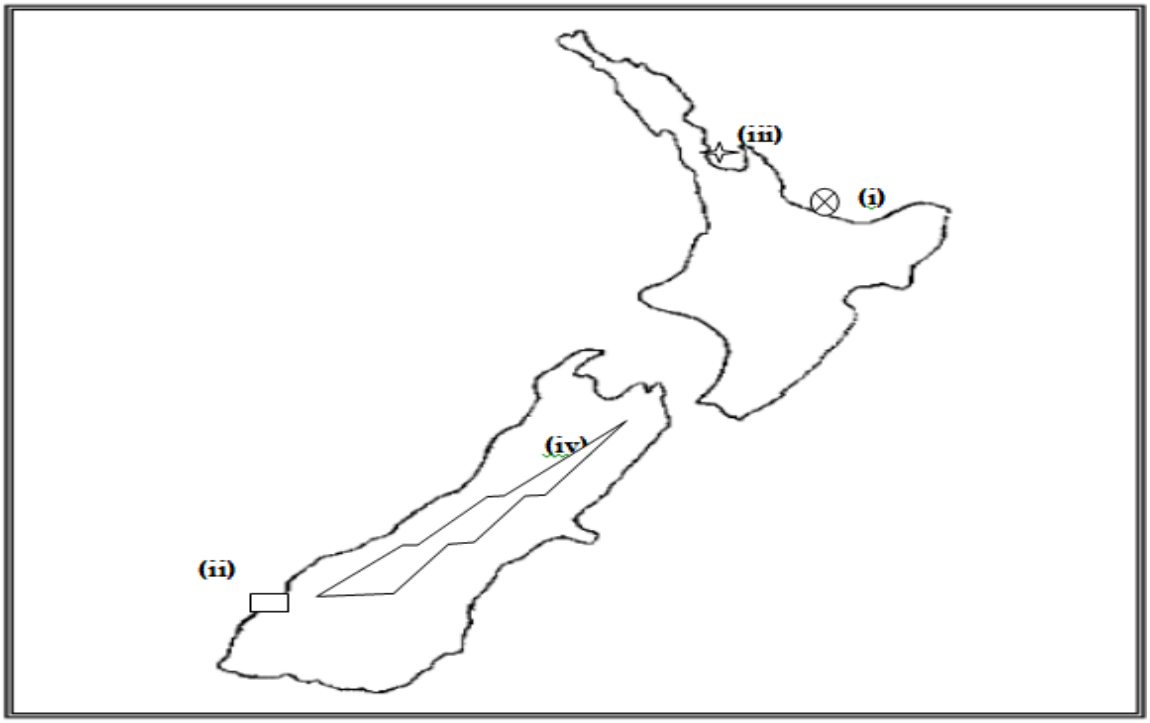

Use the map of New Zealand given below and your own knowledge to identify the features marked (i) to (iv) that are described as follows:

i. largest bay in the North Island_____ ii. A fiord._____

ii. This gulf_____ iii. mountain range _____ **(2 marks)**

A. Resource Interpretation

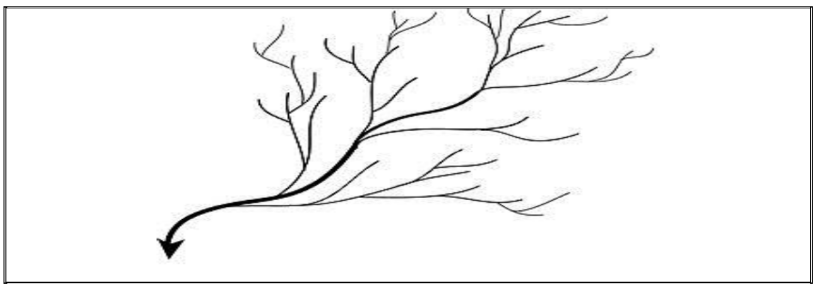

Use the resource given below and your knowledge to answer the questions that follow.

Source: *https://www.gutenberg.org*

i. Identify the **fluvial pattern** shown above. _____ **(1 mark)**

ii. State **one** characteristic feature of the above fluvial pattern.
_____ **(1 mark)**

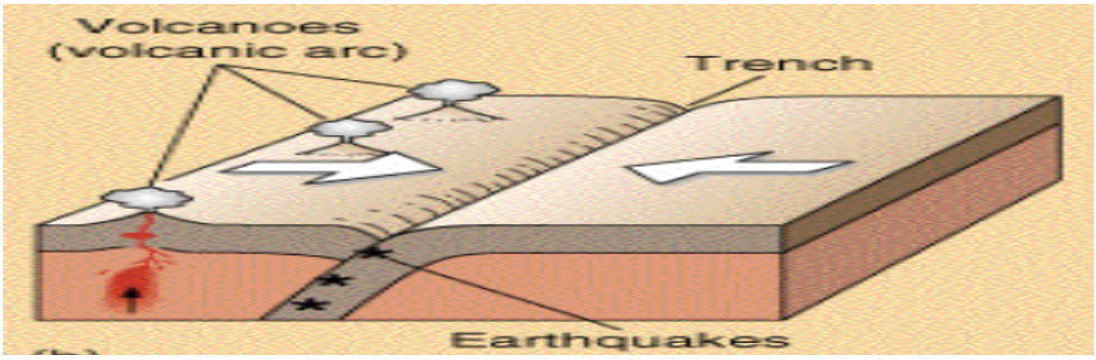

B. Use the resource given below and your knowledge to answer the question

Source : physical Geograpaphy, Year 11 Geography

i. **Identify** and **explain** the land forming process shown in the model above.
_____
_____ **(2 marks)**

ii. How the above landform feature can be utilisied by people?
_____
_____ **(2 marks)**

iii. Differentiate between **continental crust** and **oceanic crust**.
_____
_____ **(2 marks)**

THE END